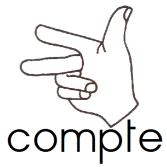

Objectifs : dénombrer jusqu'à 4. Reconnaître les chiffres jusqu'à 4.

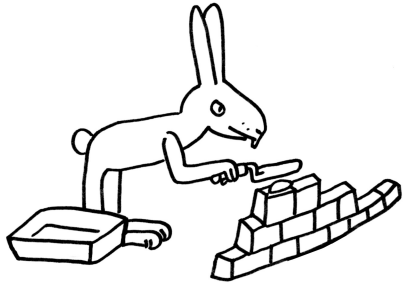

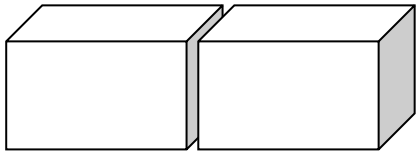

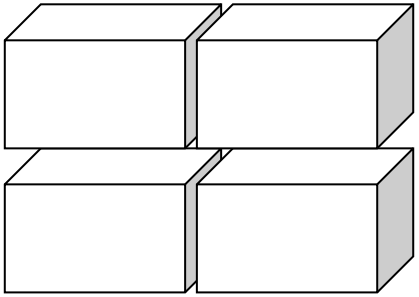

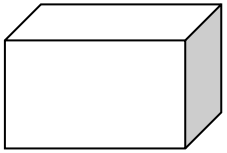

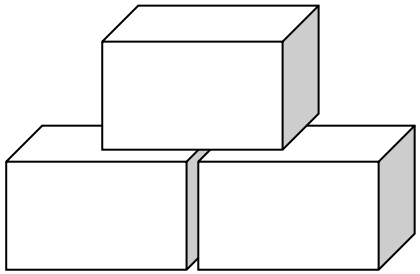

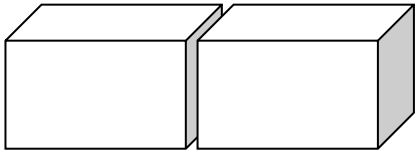

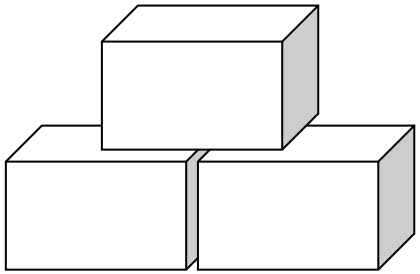

Consigne : Monsieur Brun construit un mur. Place le bon chiffre sur chaque ensemble de briques.

1	2	2
3	3	4