Compter 1 à 6

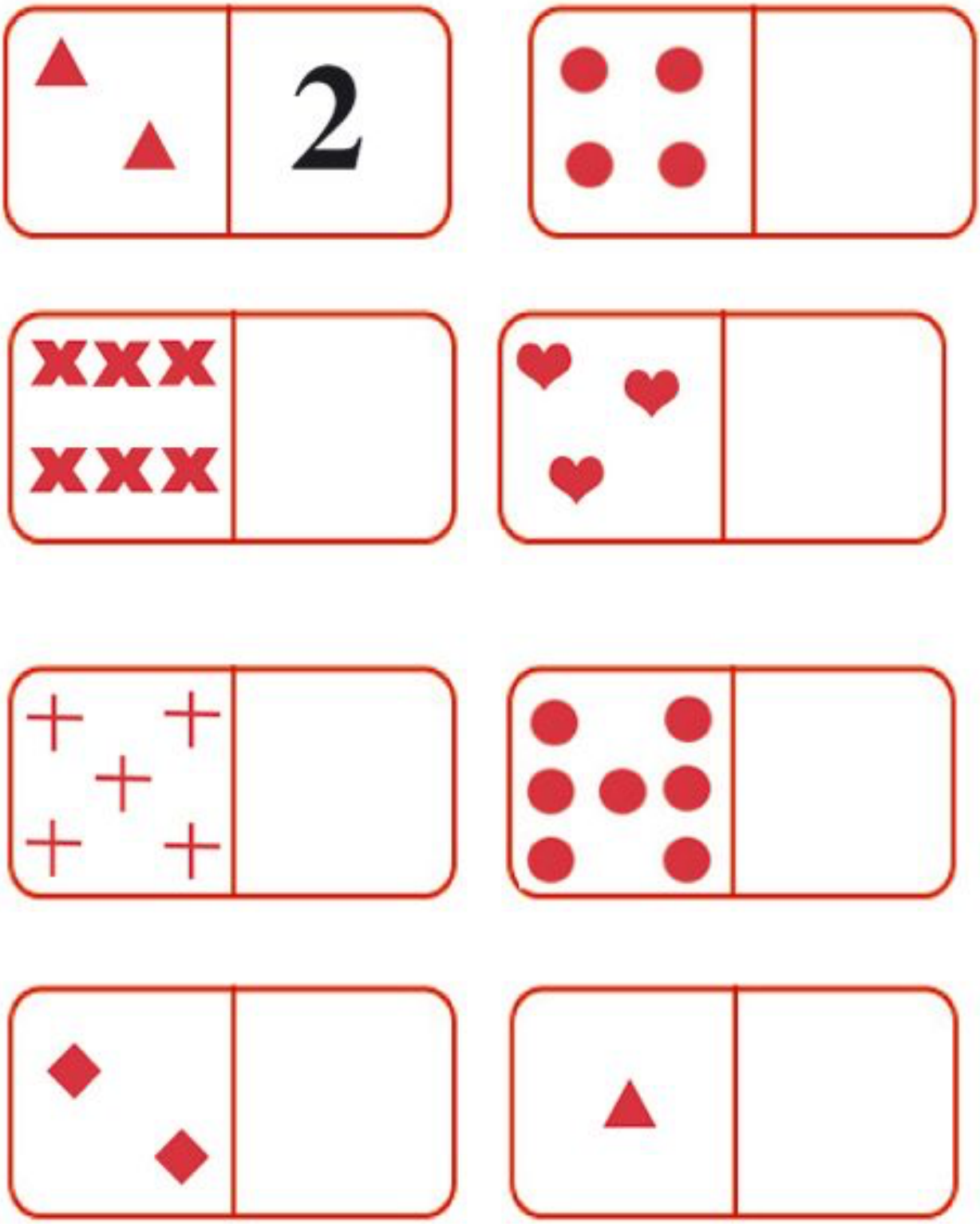

Compte les formes sur chaque domino et écris à côté le chiffre correspondant.

Tu es 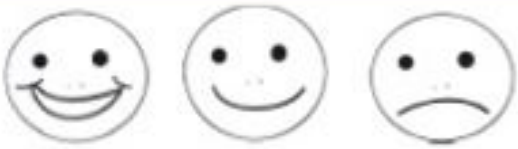 de ton travail

©