Compte sur chaque ligne le nombre de poissons et entoure le bon chiffre.

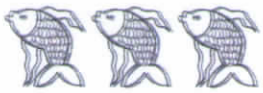 3 4 6

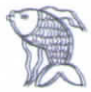 2 1 5

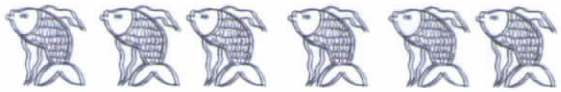 5 4 6

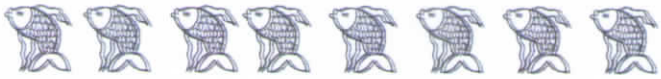 6 8 5

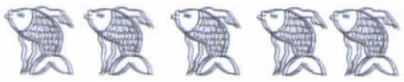 6 5 7

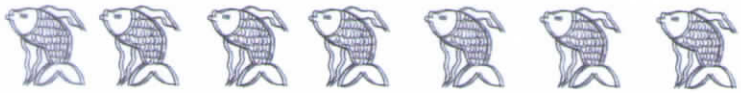 3 5 7

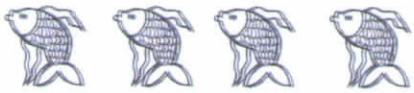 7 4 9

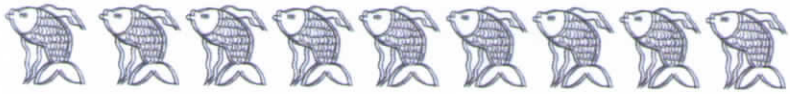 9 6 10

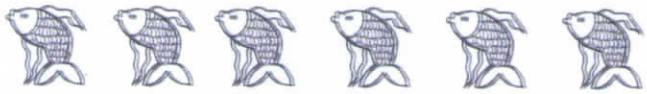 6 8 7

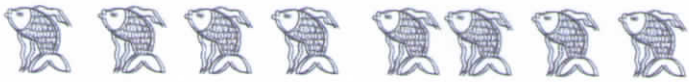 4 8 4

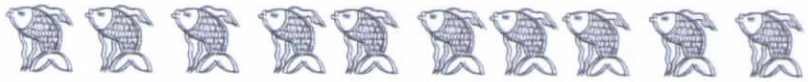 10 8 6

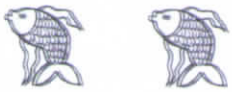 7 2 8

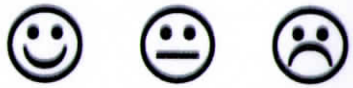

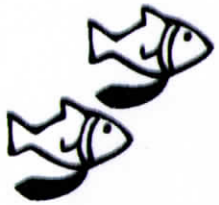

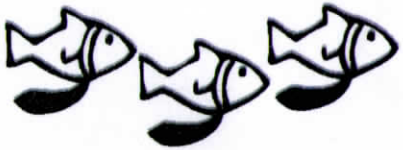

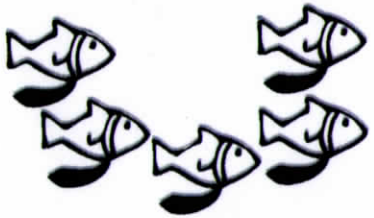

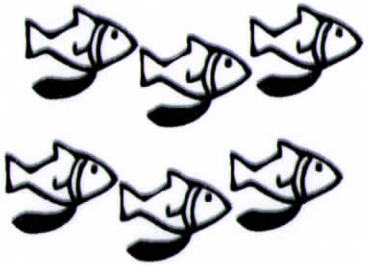

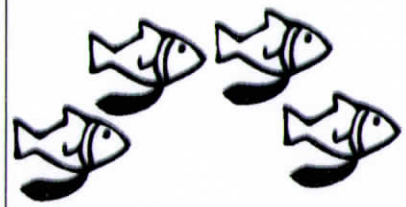

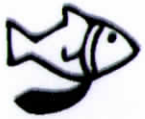

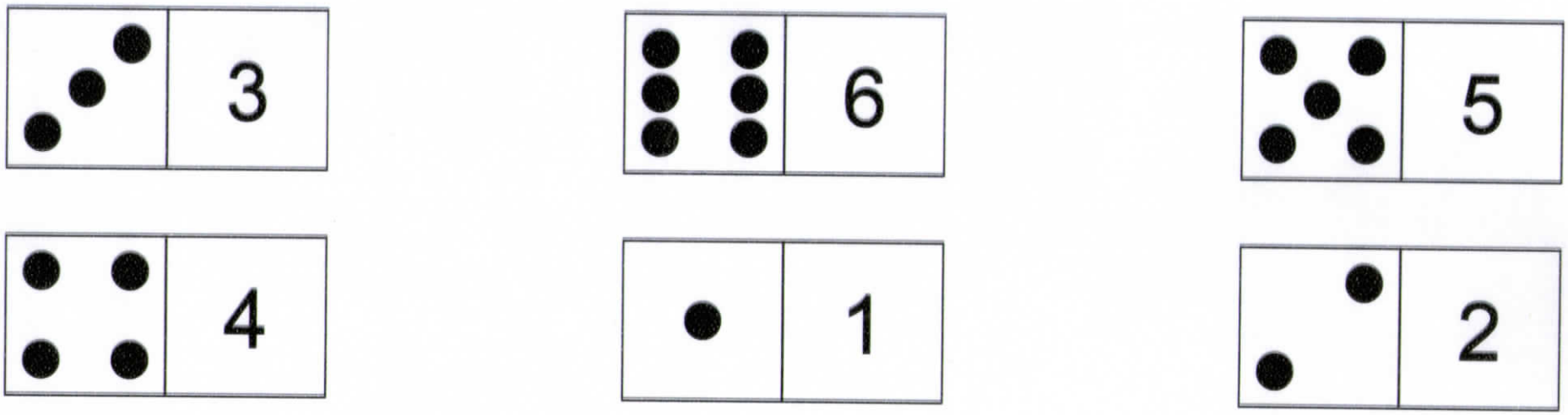

Je colle le domino correspondant au nombre de poissons.

3
6
5
4
1
2

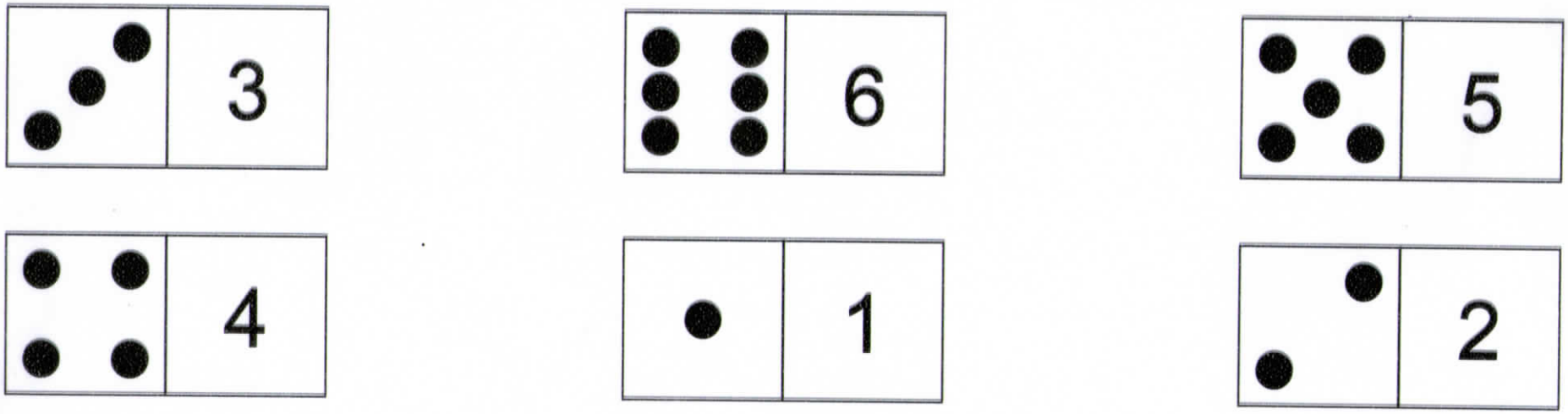
3
6
5
4
1
2

J'entoure le chiffre correspondant à la quantité de poissons.

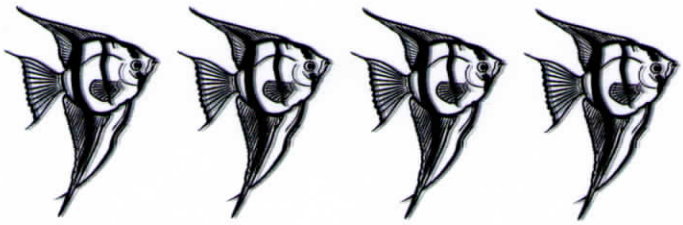

0 1 2 3 4 5

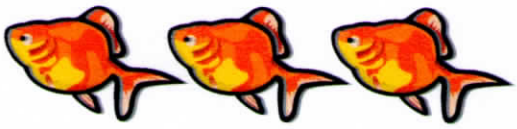

0 1 2 3 4 5

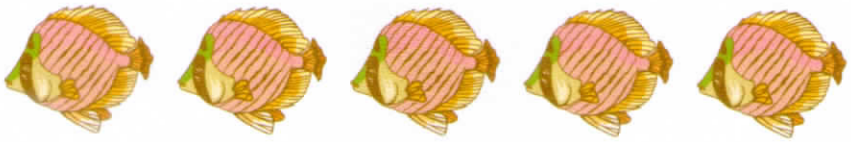

0 1 2 3 4 5

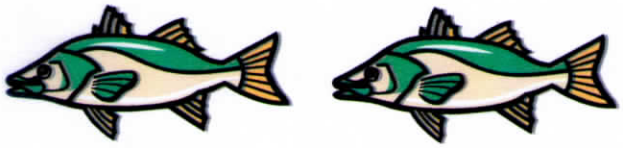

0 1 2 3 4 5

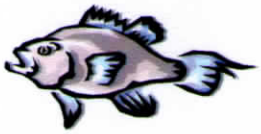

0 1 2 3 4 5

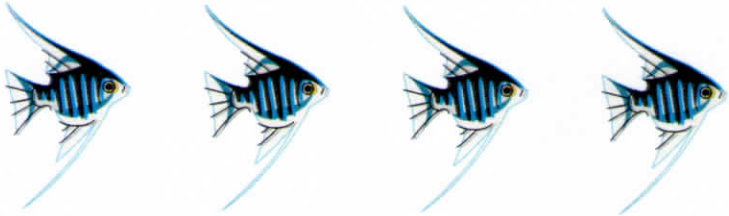

0 1 2 3 4 5