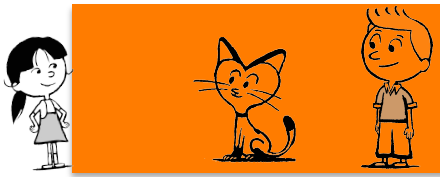

Géométrie

Fiche 1

Droites et segments

1

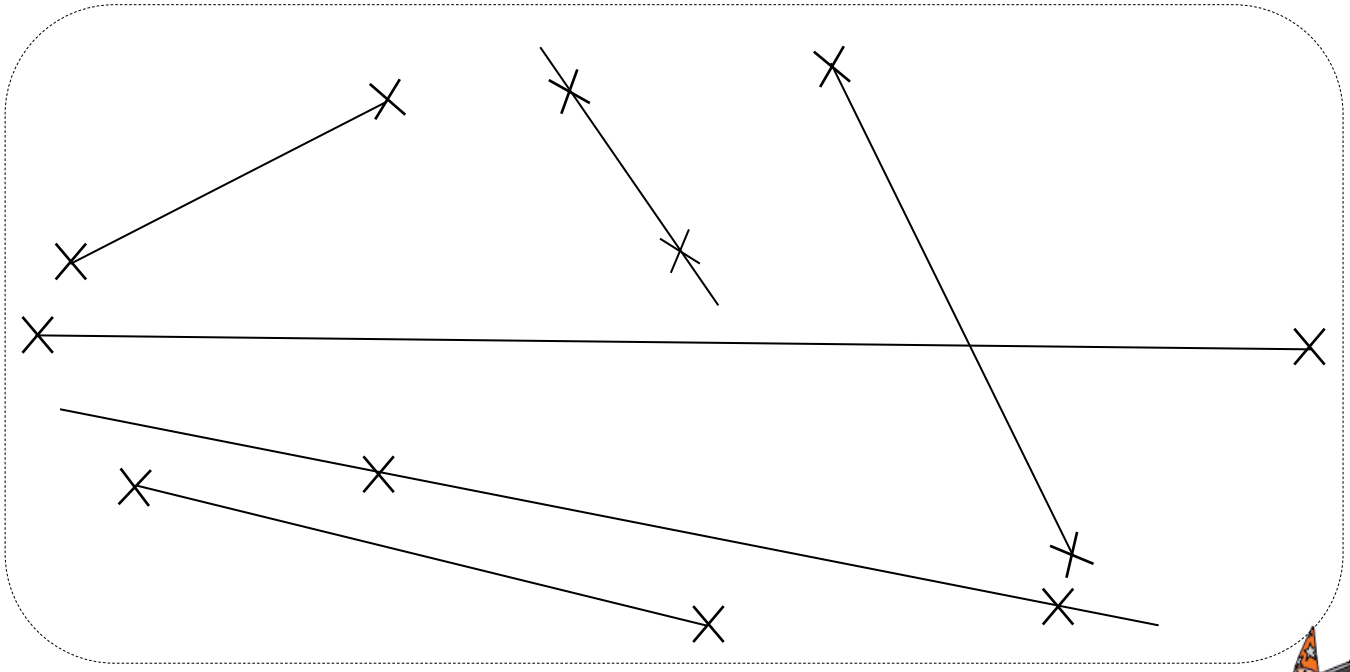

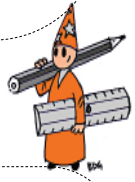

Repasse en rouge sur les droites et en bleu sur les segments.

2

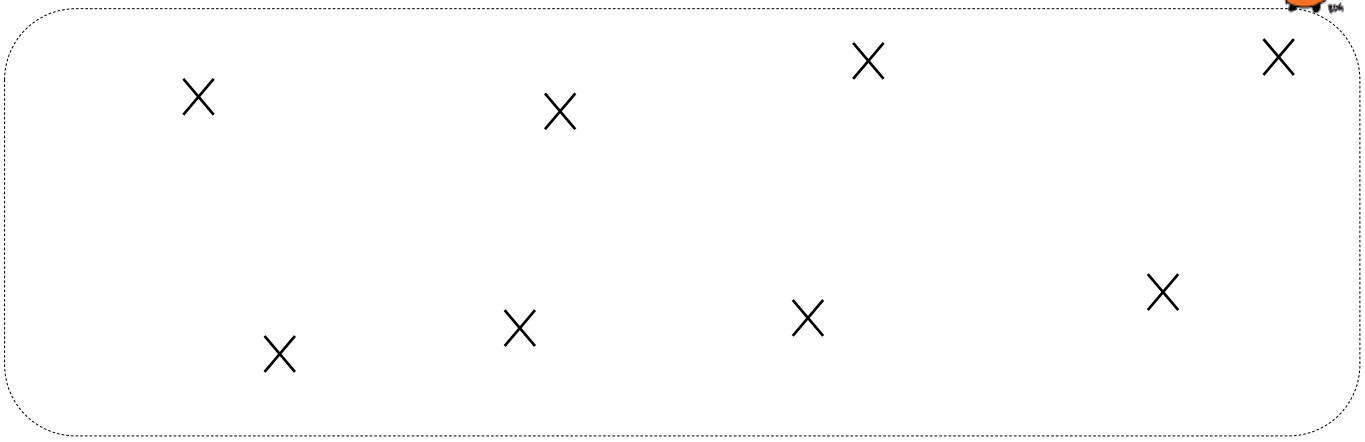

Trace 4 segments.

3

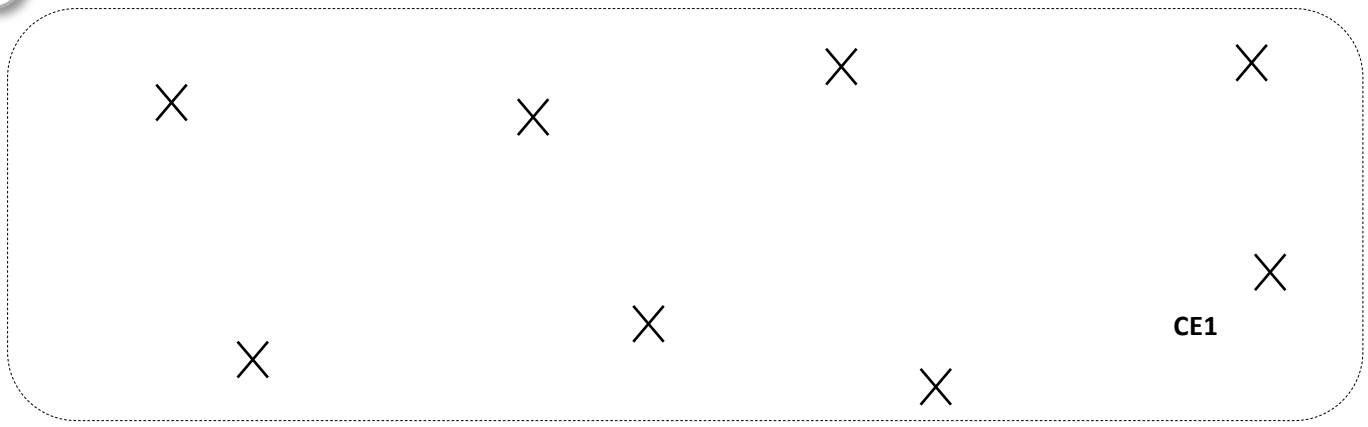

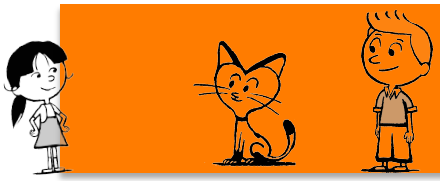

Trace 4 droites.

Géométrie

Fiche 2

Droites et segments

1 Repère les droites et les segments et complète le tableau

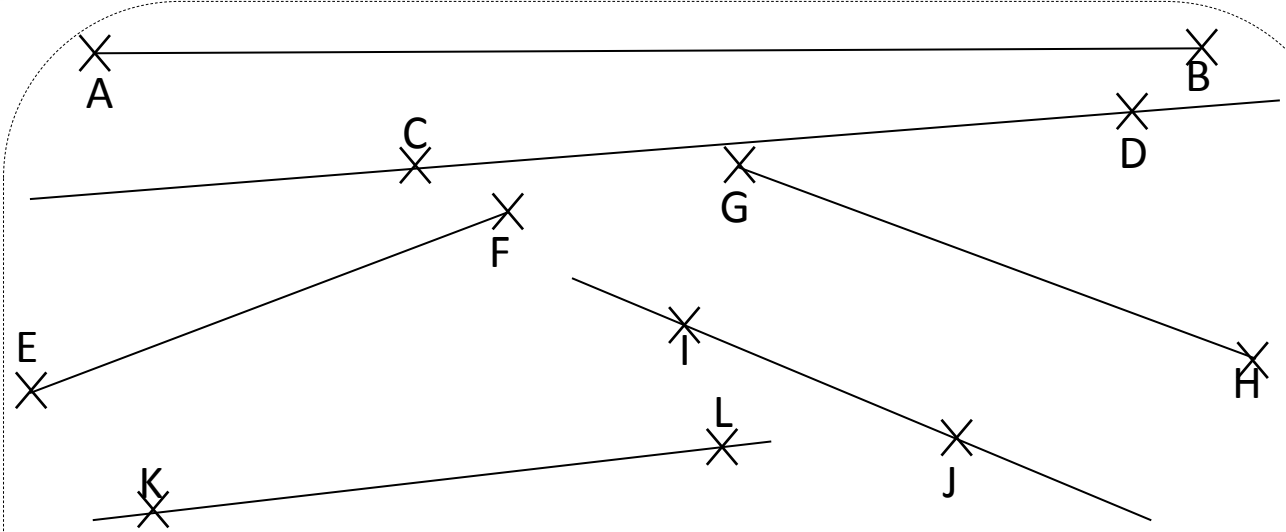

Les droites	Les segments
(CD)	[AB]

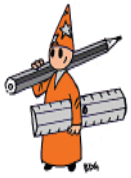

3

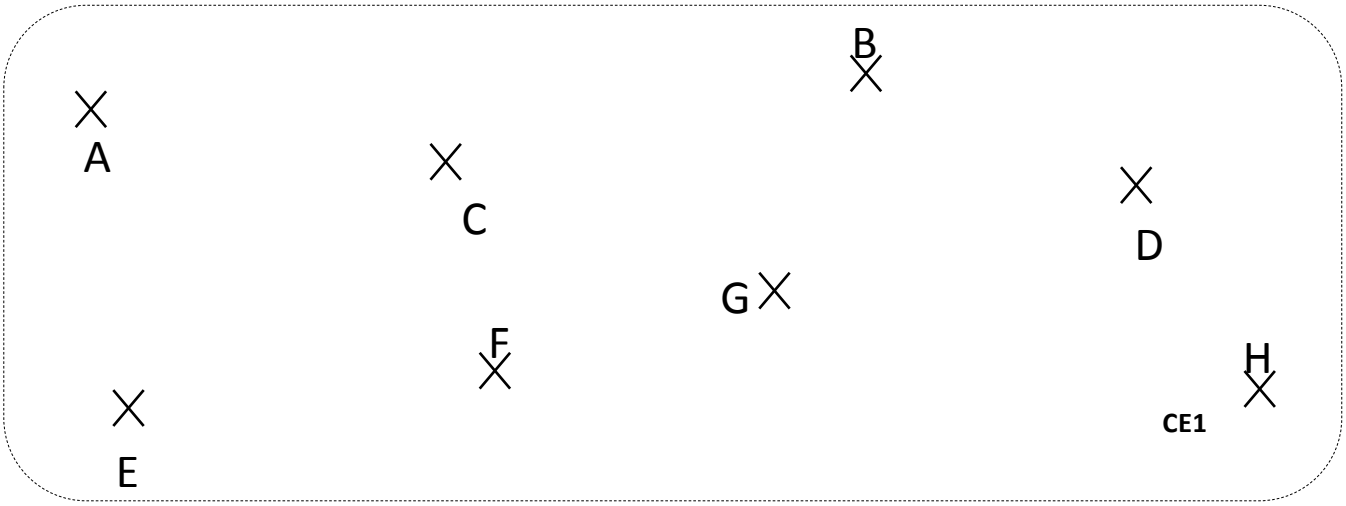

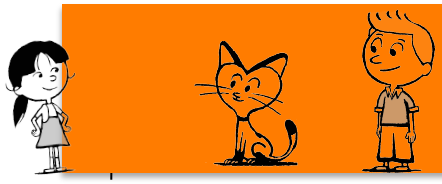

Trace les droites : (AB), (CD) et les segments [EF], [GH]

Géométrie

Fiche 3

Droites et segments

1

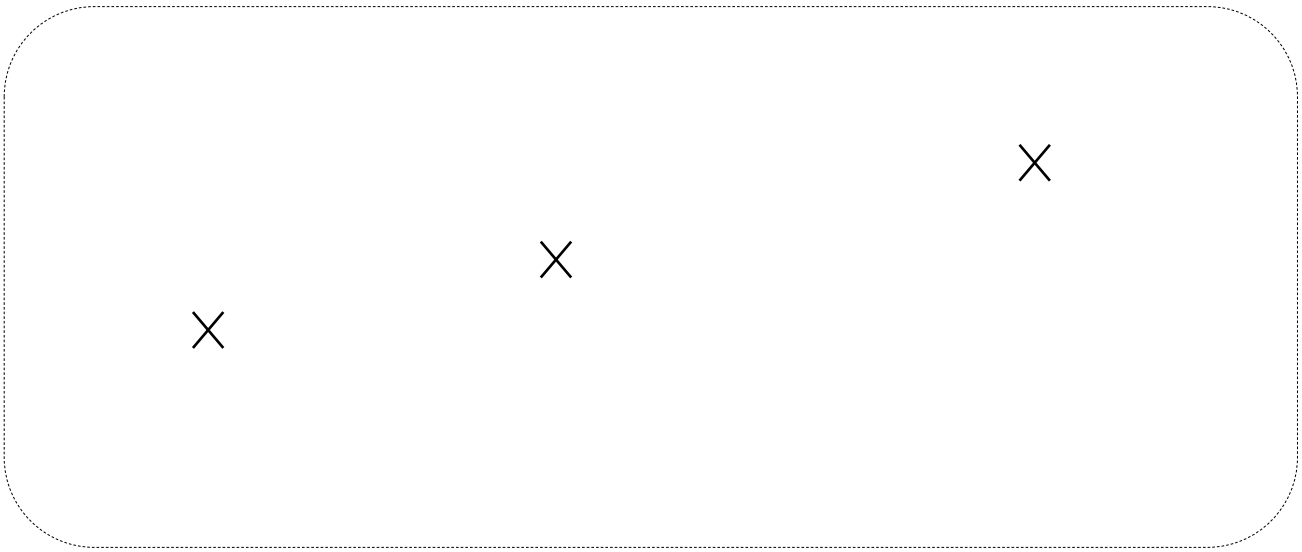

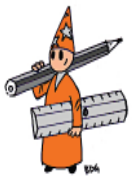

Trace la droite qui passe par les 3 points.

2

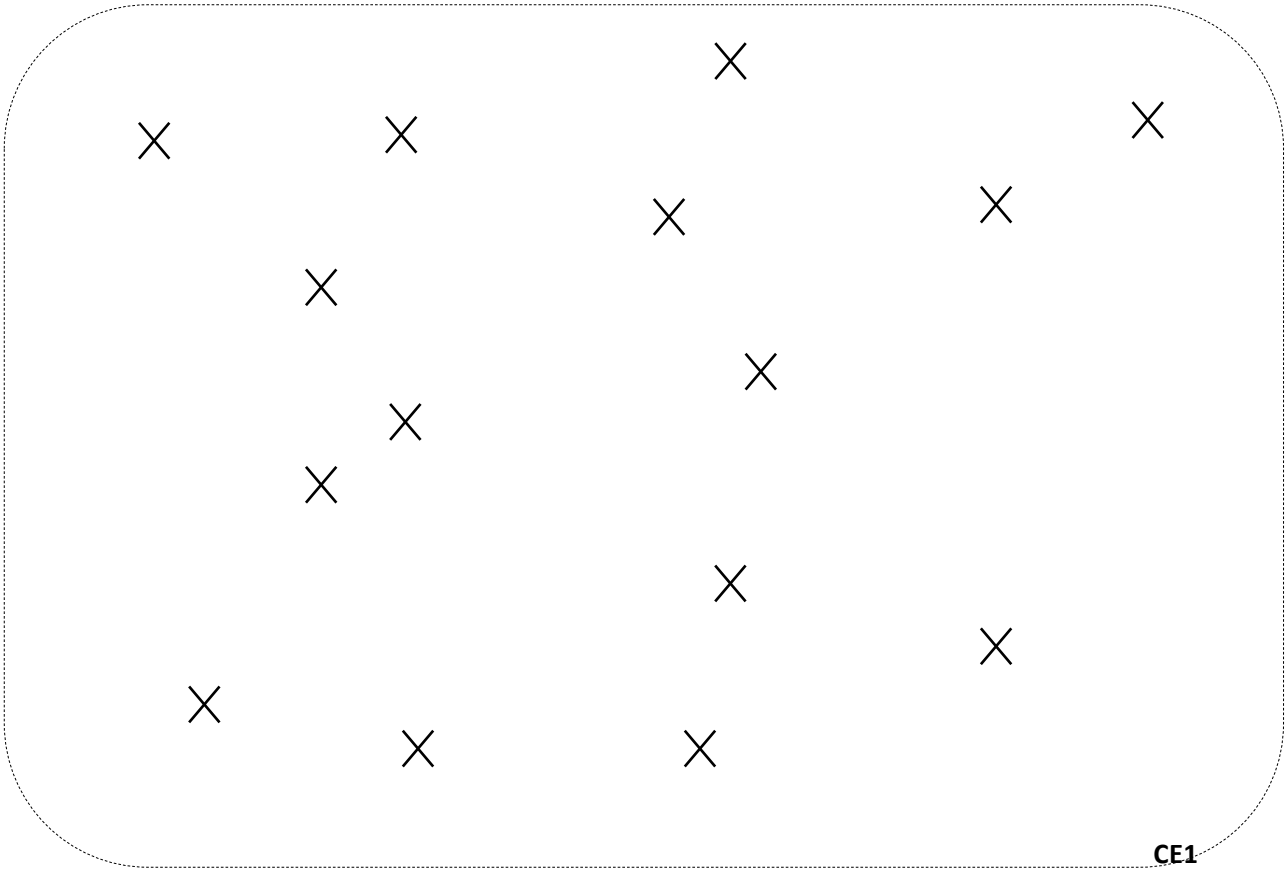

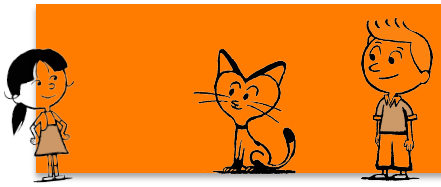

Cherche 3 points alignés et trace la droite (il y en a 3).

Géométrie

Fiche 4

Droites et segments

1 Trace un segment [AB]

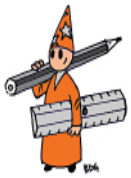

2 Trace une droite (CD), place E sur cette droite.

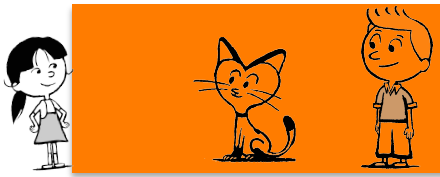

3 Que peut-on dire des points C, D, E ?

Mesures

Fiche 1

Les segments

1 Sans utiliser la règle, trouve les segments de cette longueur.

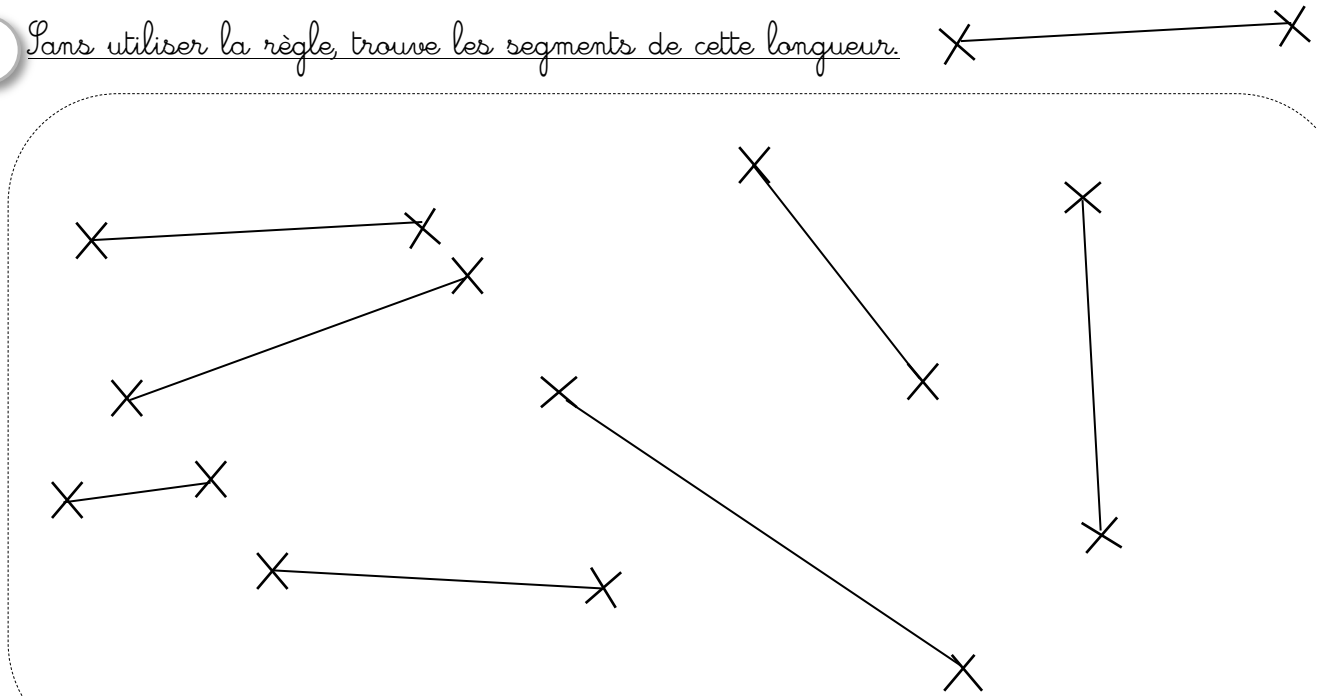

2 Sans utiliser la règle, trouve les segments de cette longueur.

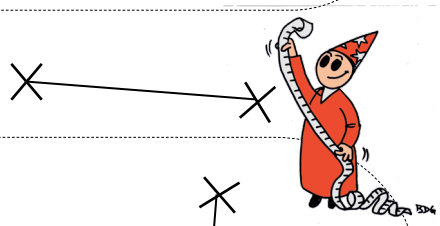

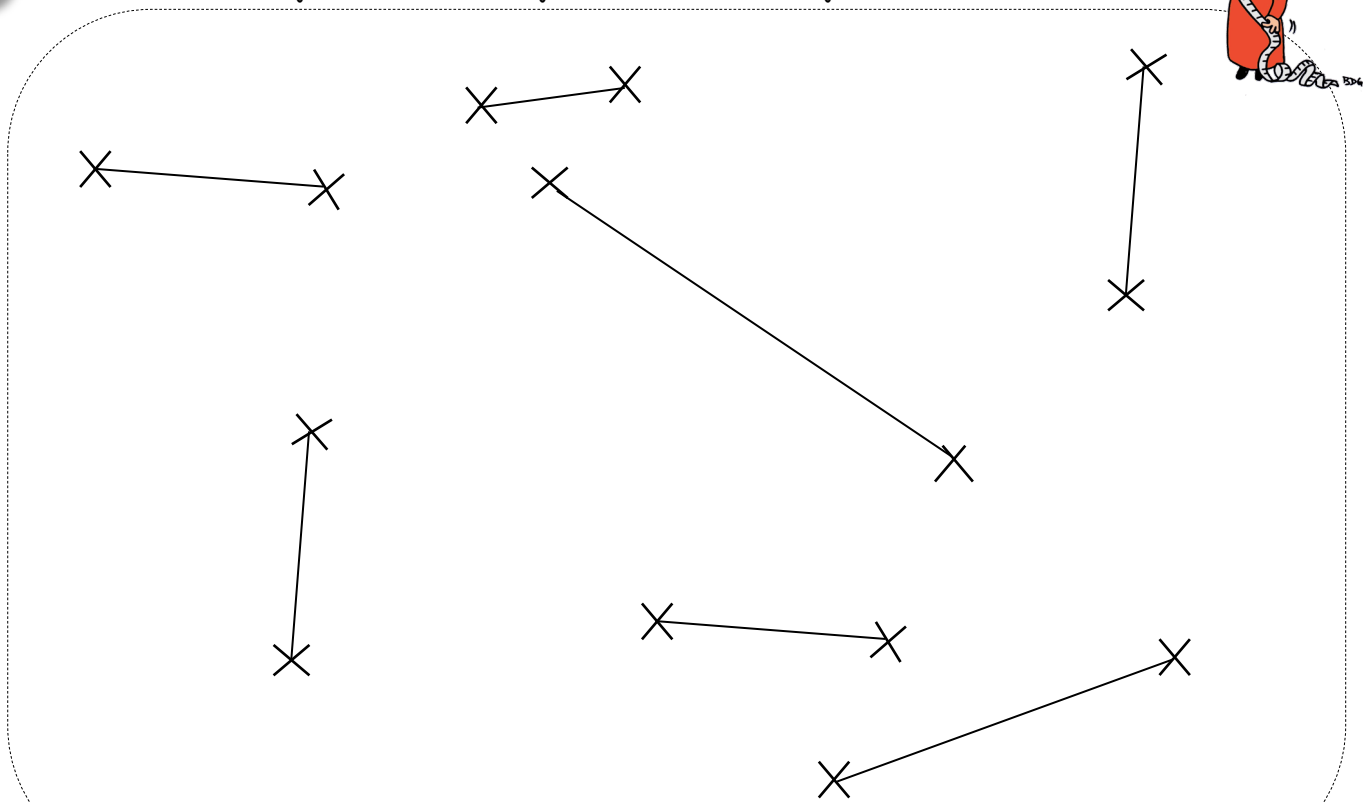

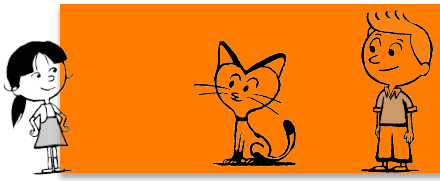

Mesures

Fiche 2

Les segments

1

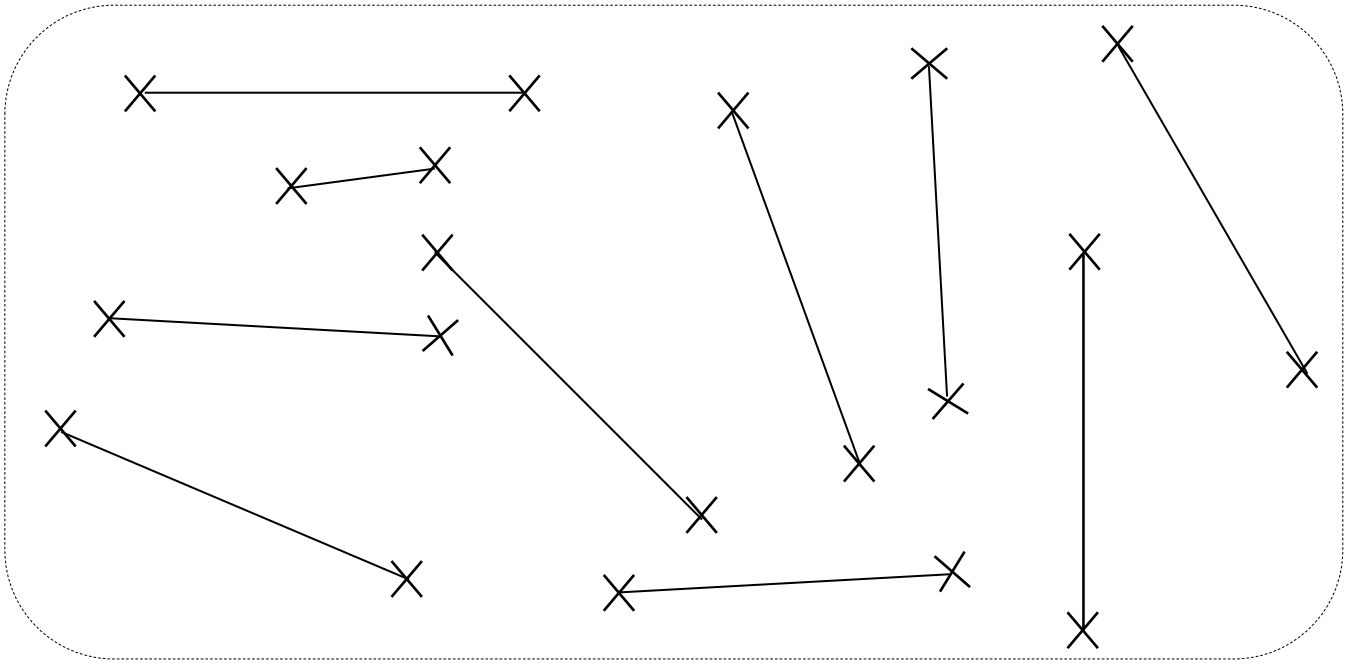

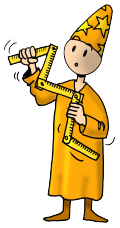

Trouve les segments qui mesurent 5 cm.

2

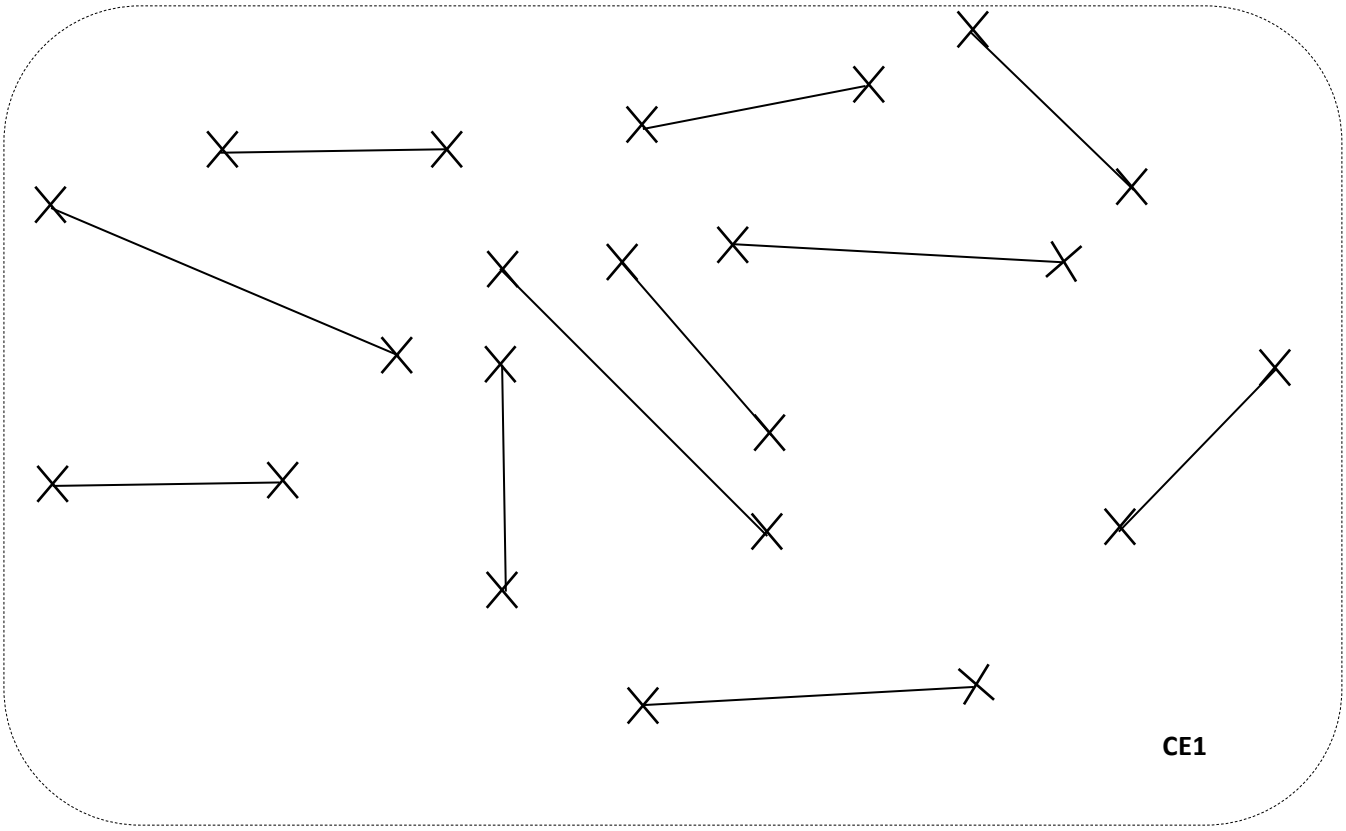

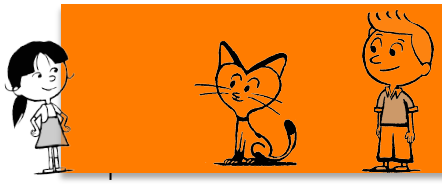

Trouve les segments qui mesurent 3 cm.

Mesures

Fiche 3

Les segments

1 Mesure les différents segments et complète le tableau

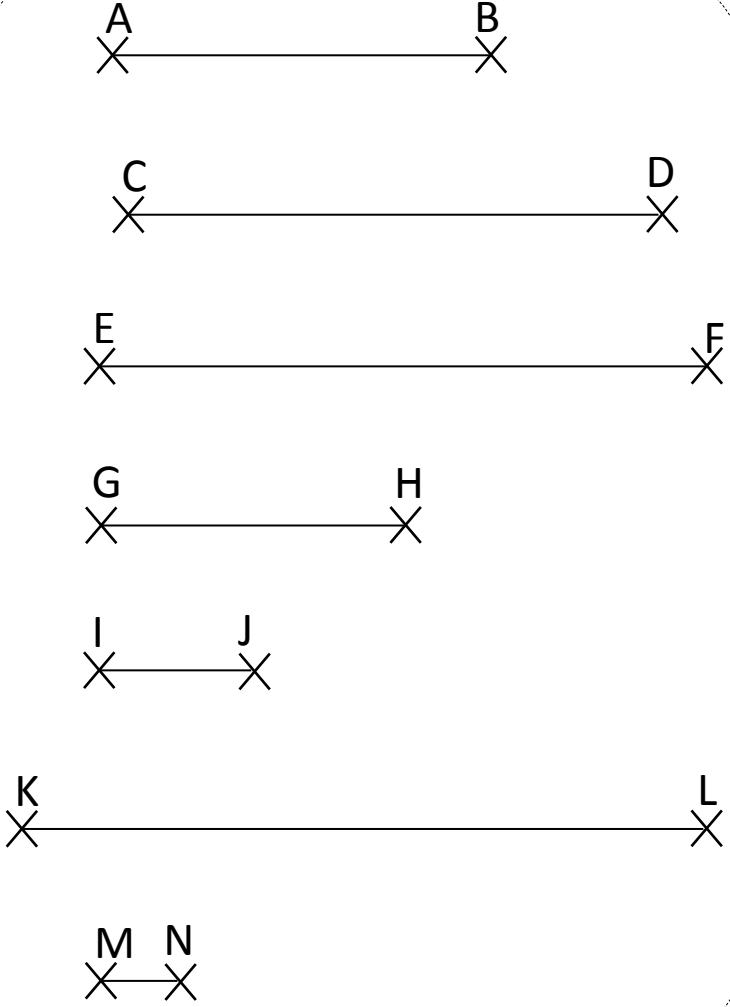

AB	cm
CD	
EF	
GH	
IJ	
KL	
MN	

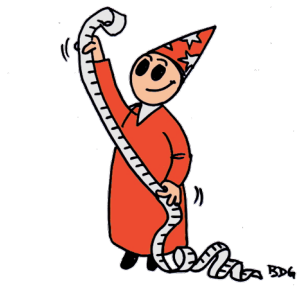

2

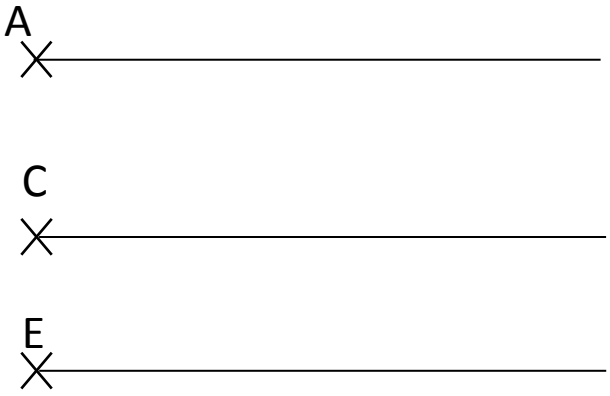

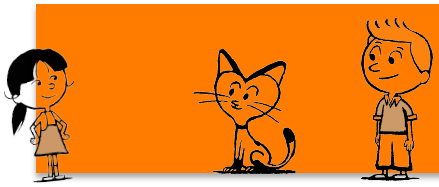

Place le point B tel que [AB] mesure 4 cm

Place le point D tel que [CD] mesure 3 cm

Place le point F tel que [EF] mesure 7 cm

Mesures

Fiche 4

Les segments

1

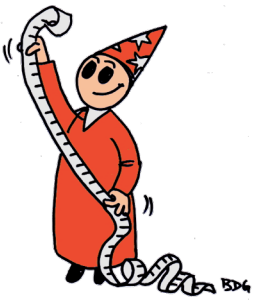

Trace les segments à la longueur demandée.

A

C

E

G

I

K

M

AB	1 cm
CD	2 cm
EF	3 cm
GH	4 cm
IJ	5 cm
KL	6 cm
MN	7 cm

2

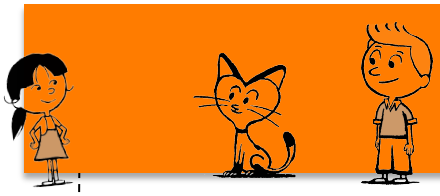

Mesure [AB]

A B AB = _____ cm _____mm

E F EF = _____ cm _____mm

G H GH = _____ cm _____mm

Mesures

Fiche 5

Les segments

1 Mesure les segments et complète les tableaux.

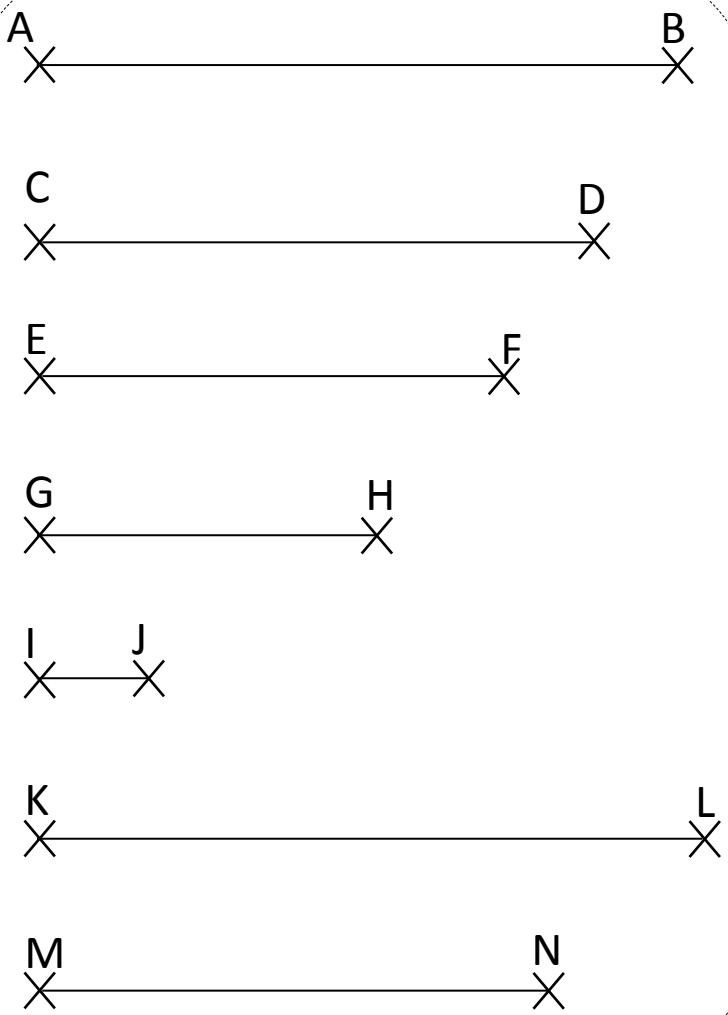

AB	cm mm
CD	
EF	
GH	
IJ	
KL	
MN	

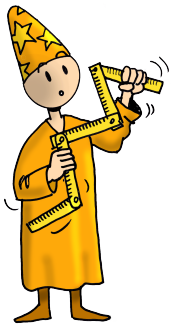

2

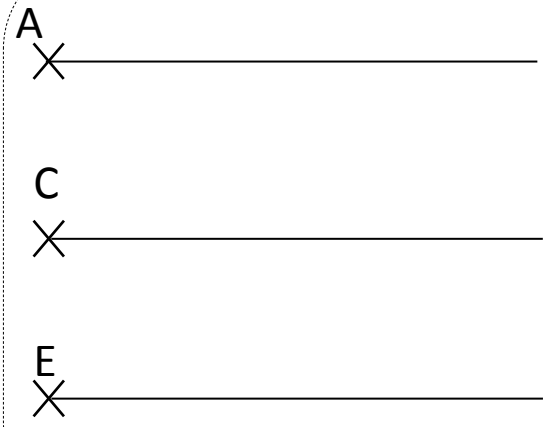

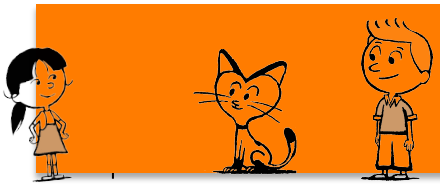

Place le point B tel que [AB] mesure 4 cm 8 mm

Place le point D tel que [CD] mesure 6 cm 1 mm

Place le point F tel que [EF] mesure 5 cm 9 mm

Mesures

Fiche 6

Les segments

1

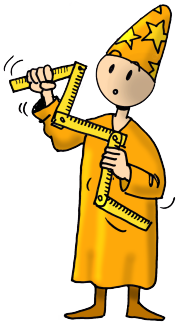

Trace les segments à la longueur demandée.

A

C

E

G

I

K

M

AB	5 cm 5 mm
CD	4 cm 1 mm
EF	8 cm 2 mm
GH	6 cm 3 mm
IJ	2 cm 8 mm
KL	3 cm 7 mm
MN	1 cm 9 mm

2 Trace AB = 8 cm ; EF = 9 cm 5 mm ; GH = 7 cm 3 mm