


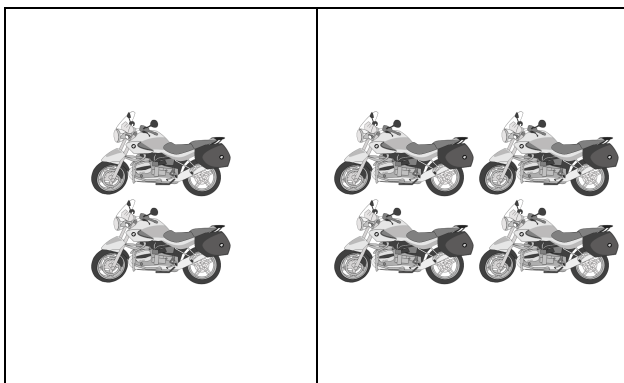






Prénom : _____

date : _____

Mathématiques : Comparer des quantités

A chaque fois, entoure là où il y a le plus d'objets.



A chaque fois, entoure là où il y a le plus d'animaux.

