Réunion de quantité

Écrire l'opération.

Jeu de la boite.

Calcul

Fiche n°**6A**

lundi	mardi	mercredi	jeudi	vendredi	samedi	dimanche	/ /

1 Ecris l'opération et indique combien de billes il y aura dans la boite :

3+2=5

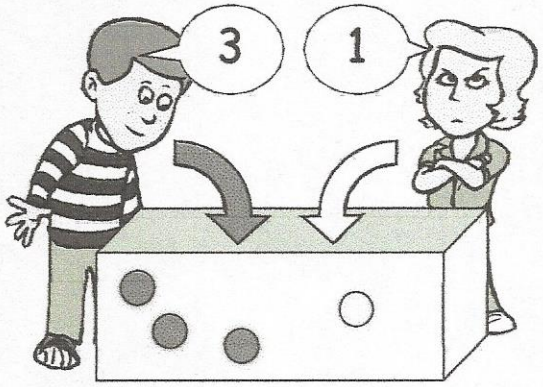

3 + 1 = 4

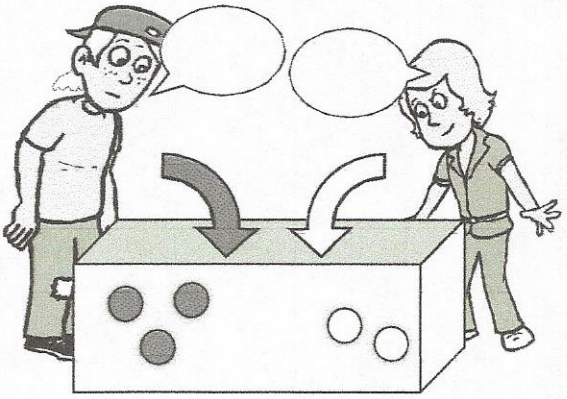

___ + ___ = ___

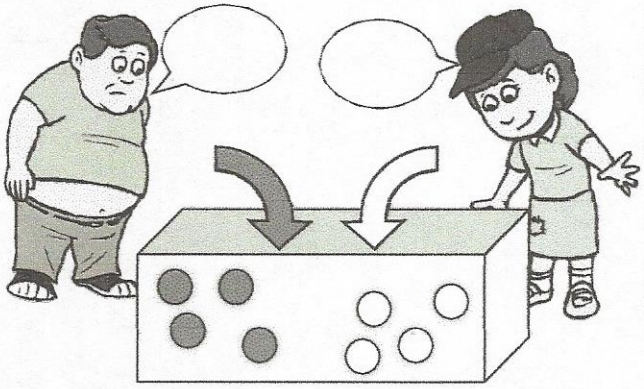

___ + ___ = ___

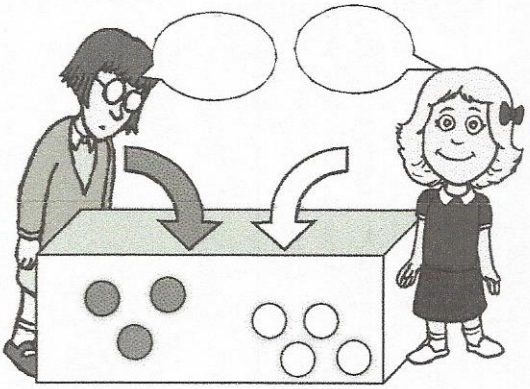

___ + ___ = ___

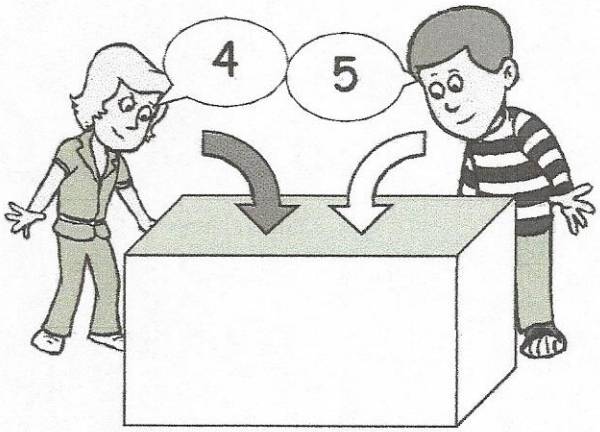

___ + ___ = ___

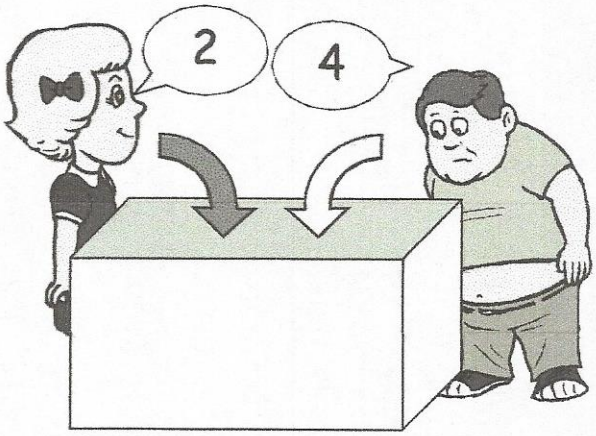

___ + ___ = ___

Potâme.

Pour t'aider : Regarde ta leçon Utilise des outils (BN, buchettes...)