Les formes planes

Identifier les formes

Géométrie

Fiche n°

lundi	mardi	mercredi	jeudi	vendredi	samedi	dimanche	/ /

1 Observe les formes et complète le tableau.

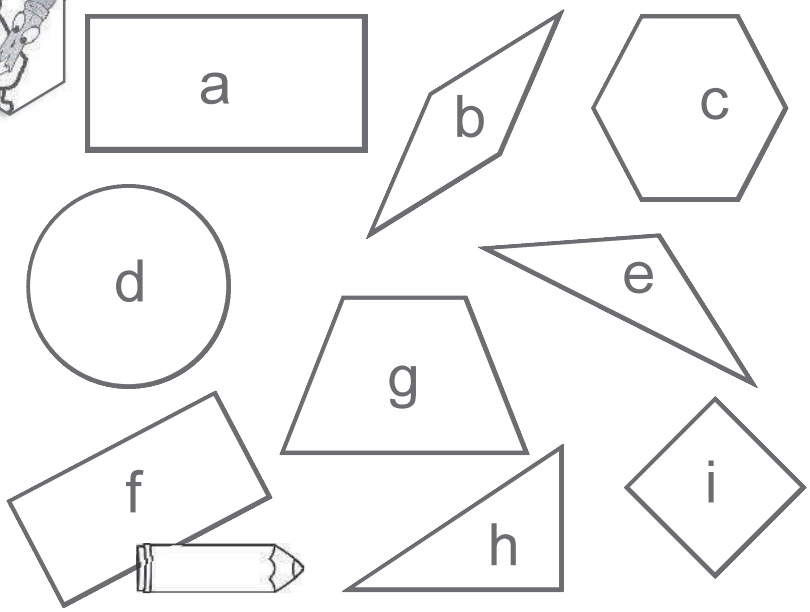

carrés		
cercles		
rectangles		
triangles		

2 Reproduis la figure du modèle à l'aide des formes découpées

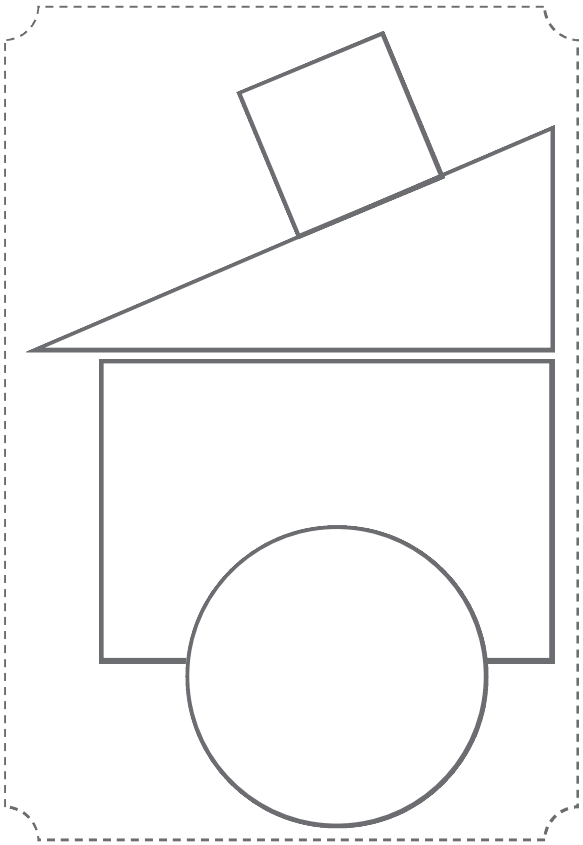

Gabarits (sur bristol) à découper pour faire les figures du n°2 page 6 sur les formes.

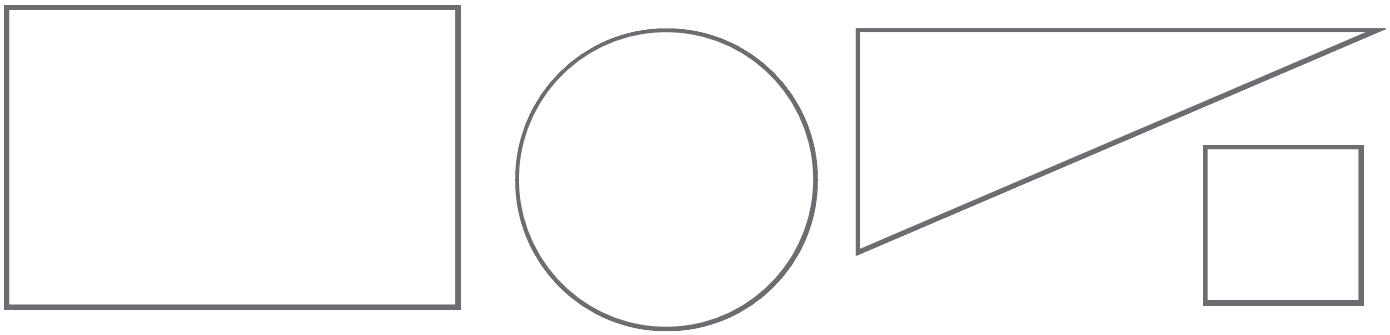

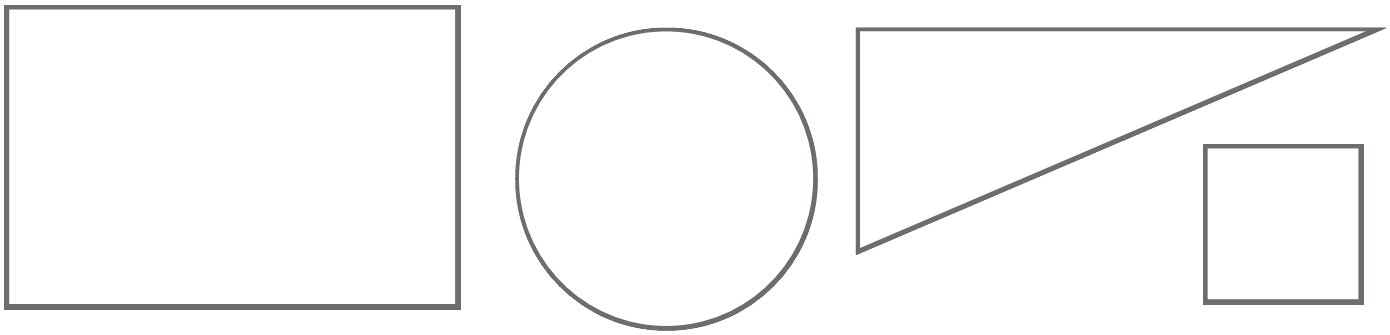

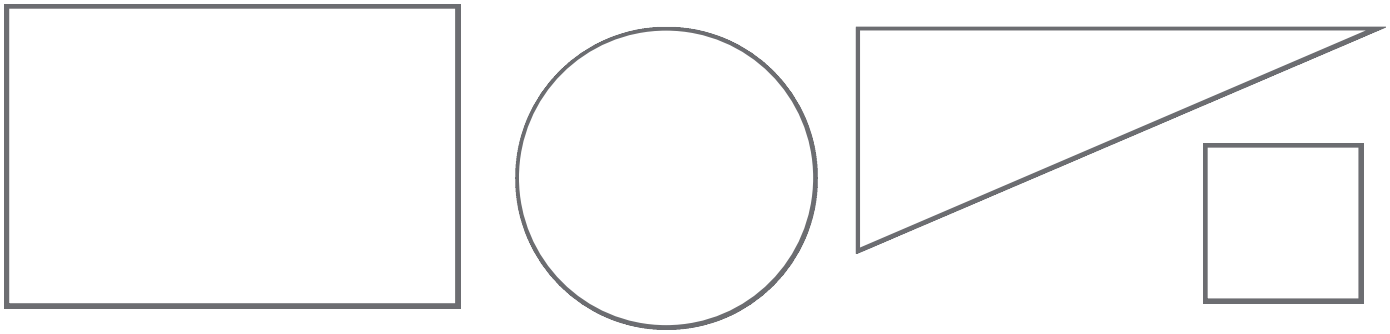

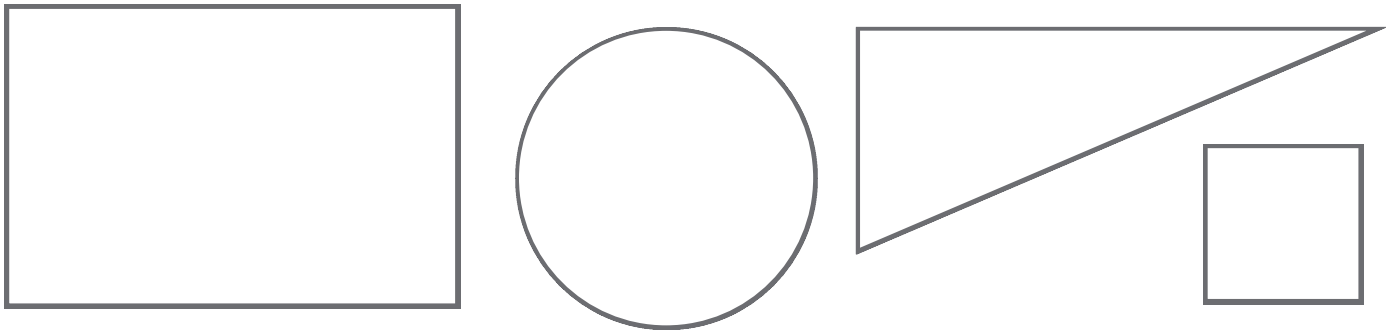

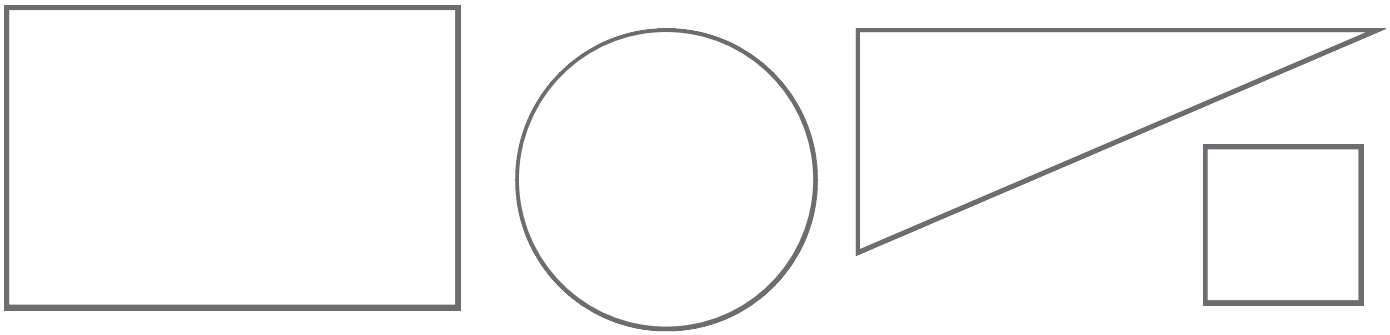