MATHEMATIQUES

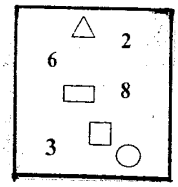

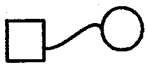

Relie chaque ensemble à la bonne étiquette.

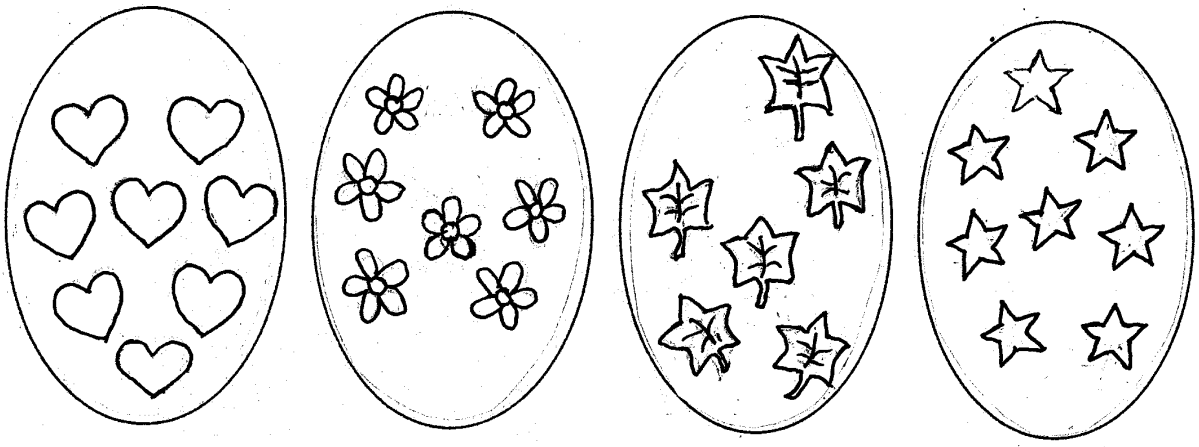

8 7 6

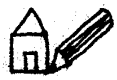

Dessine dans chaque ensemble ce qui est demandé par les étiquettes.

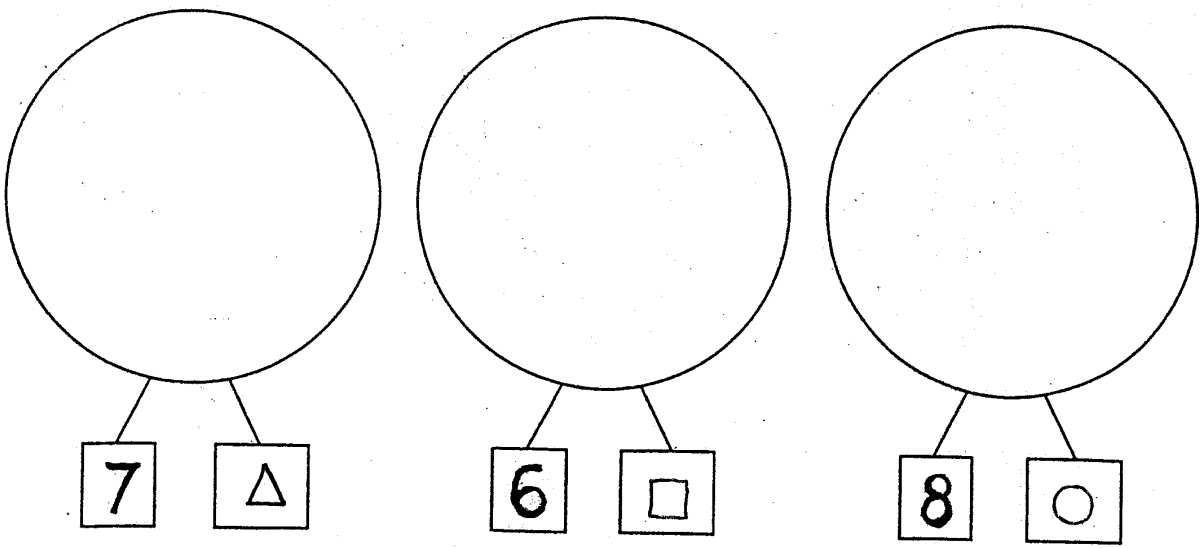