DIRE ET ÉCRIRE DES NOMBRES

DE 20 À 69

1.16

Élève : .....

Date : .....

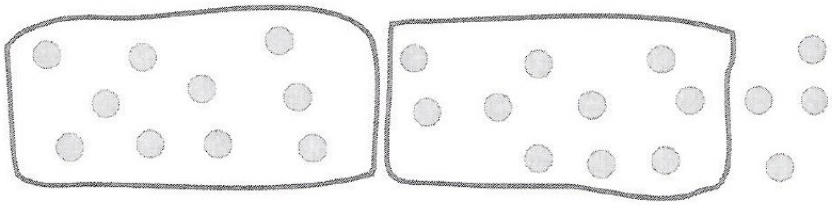

▶ **24**

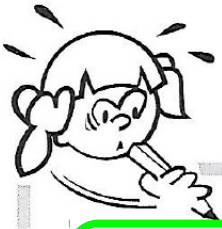

Fais des paquets de dix,
puis calcule le nombre de jetons.

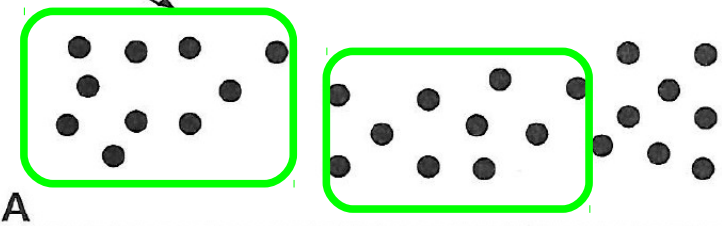

A

▶ 28

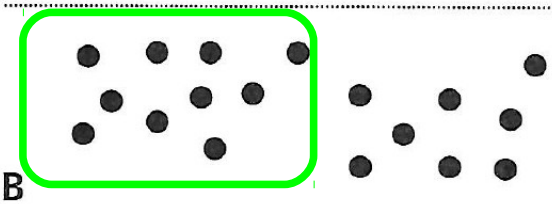

B

▶ 18

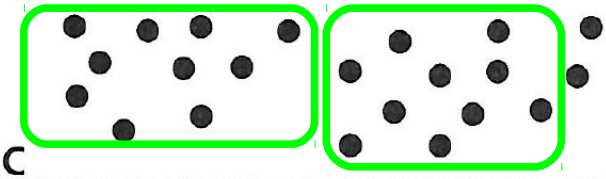

C

▶ 22

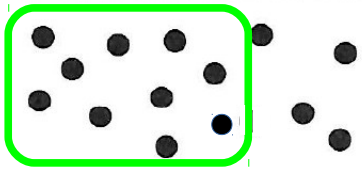

D

▶ 14

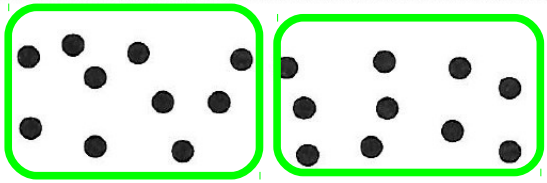

E

▶ 20

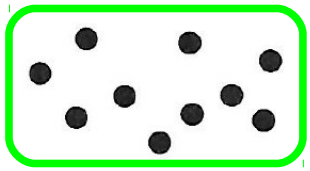

F

▶ 10

DIRE ET ÉCRIRE DES NOMBRES

DE 20 À 69

1.17

Élève : .....

Date : .....

25 ▶ 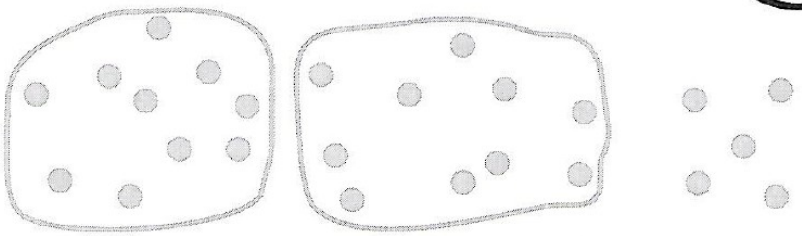

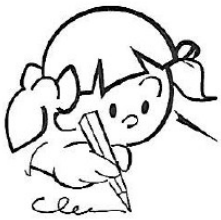

Dessine le nombre de jetons correspondant aux nombres écrits dans les étiquettes (tu peux faire des paquets de 10 pour t'aider).

15 ▶ 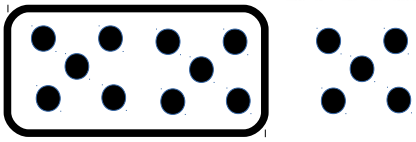

20 ▶ 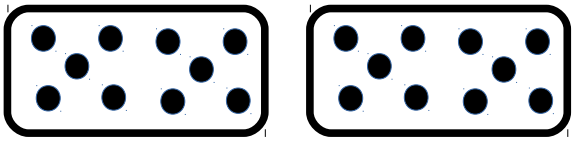

12 ▶ 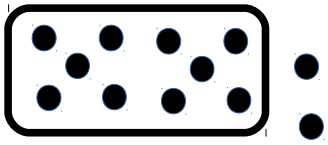

27 ▶ 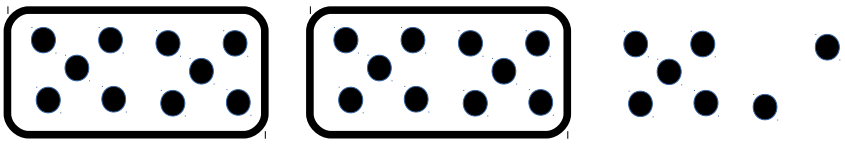

10 ▶ 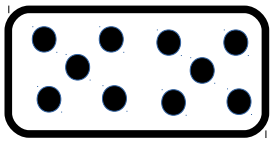

21 ▶ 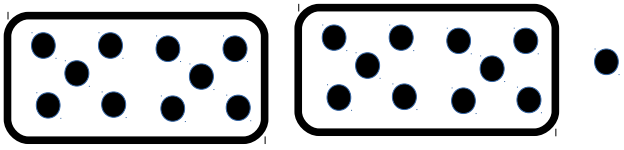