Défi

Les formes logiques

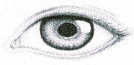

Compléte les tableaux avec les formes qui manquent.

Observe

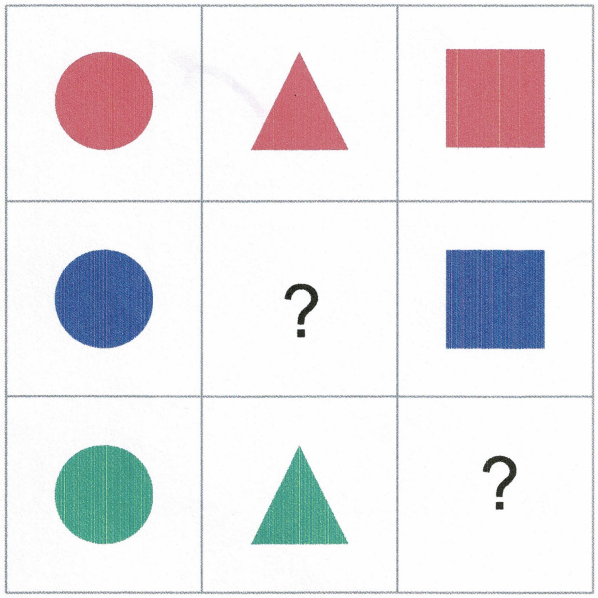

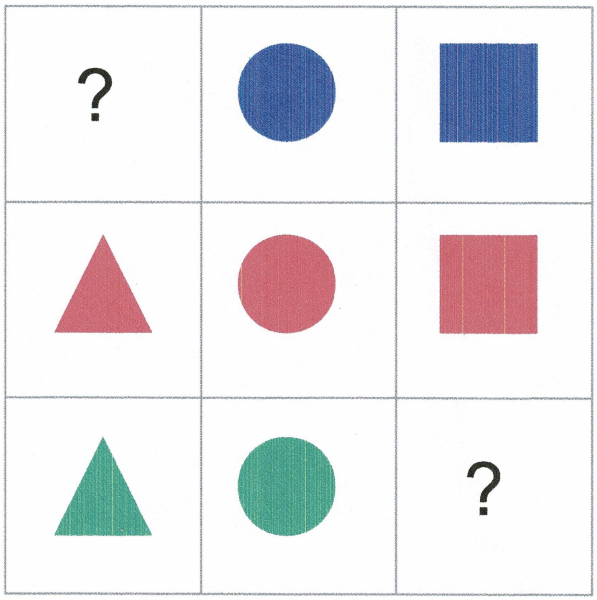

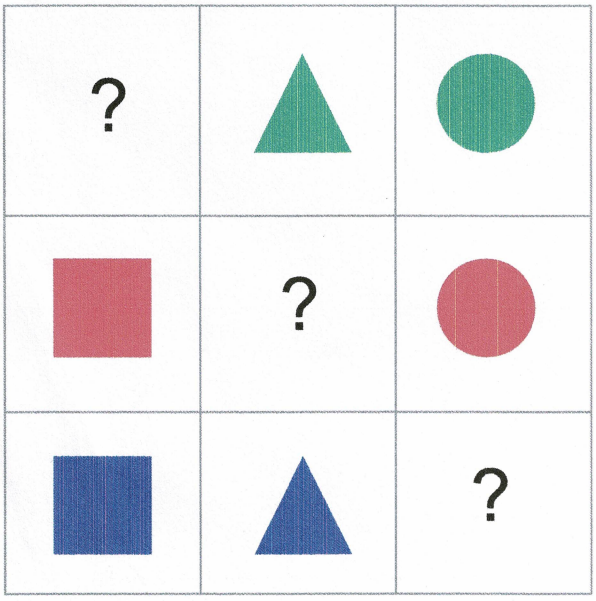

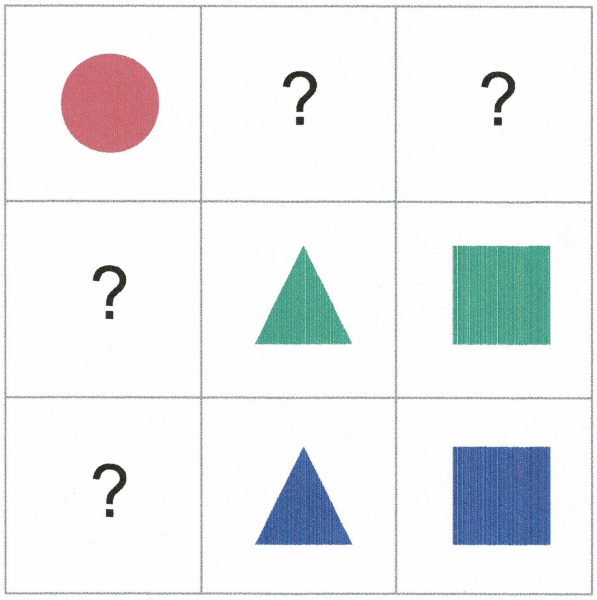