Prénom : _____ Date : _____

	LES NOMBRES	Evaluation	

1. Dictée de nombres de 0 à 20. (10 points)

2.

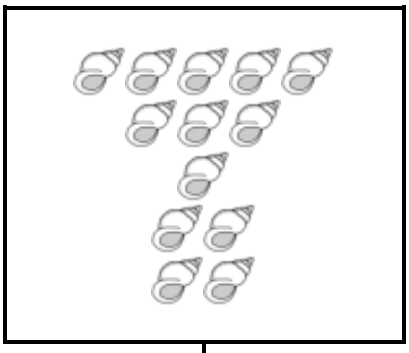

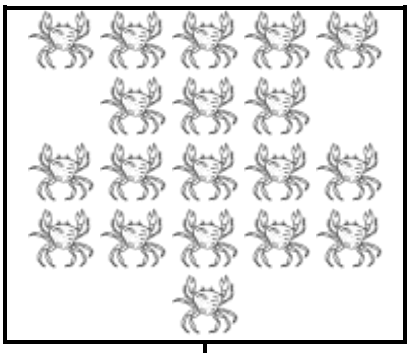

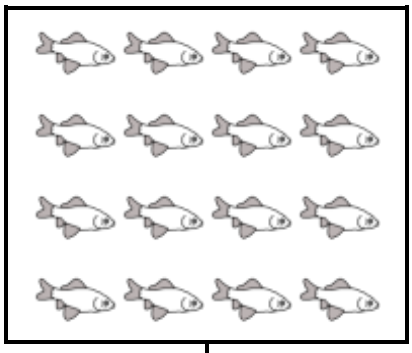

Dénombre chaque collection. (3 points)

3.

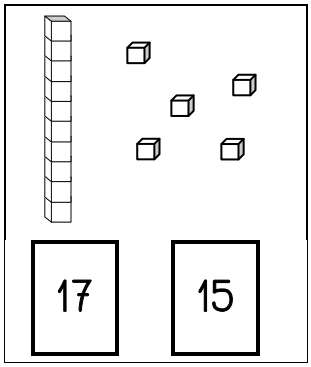

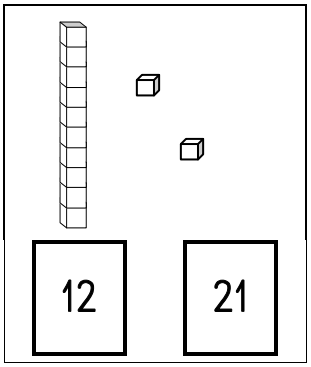

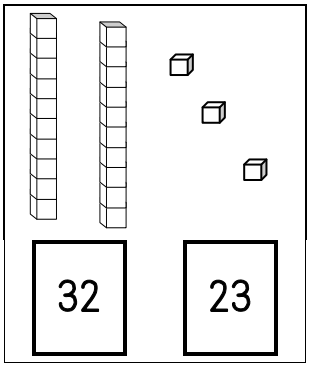

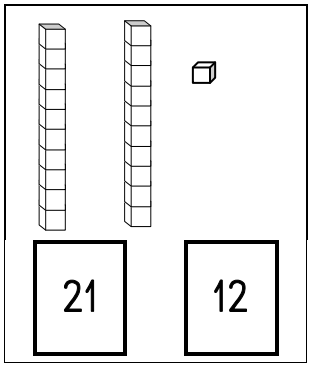

Colorie le nombre représenté. (4 points)

4.

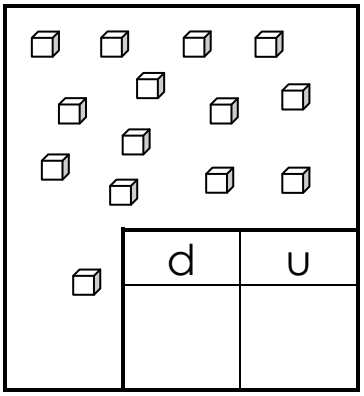

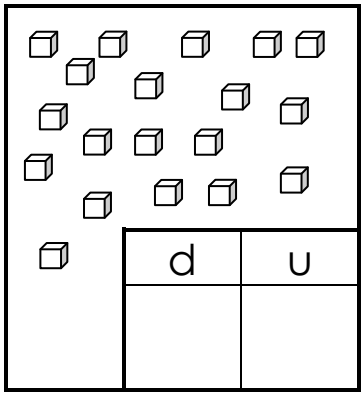

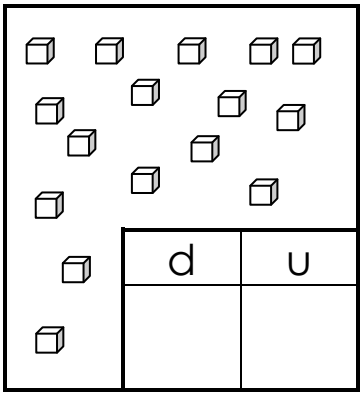

Groupe par dix et complète le tableau. (3 points)

Reproduction interdite hors du cadre de la classe

© Les coccinelles