Name: _____

Measuring Centimeters

~~Measure each object with the ruler shown. Round to the nearest centimeter.~~

Ecris la mesure de l'objet en cm ou en cm et mm

a.

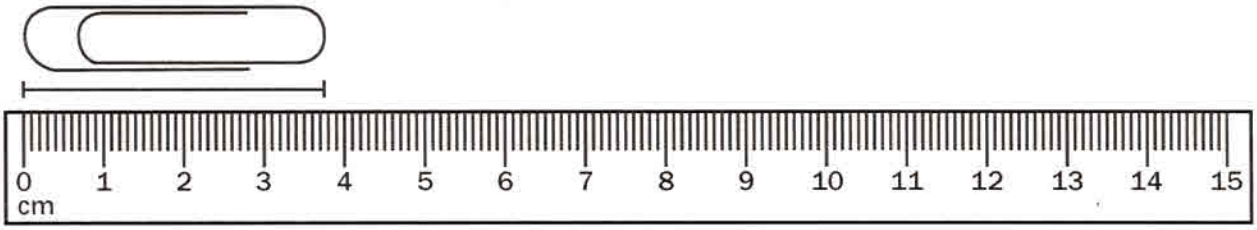

3 cm 8 mm

b.

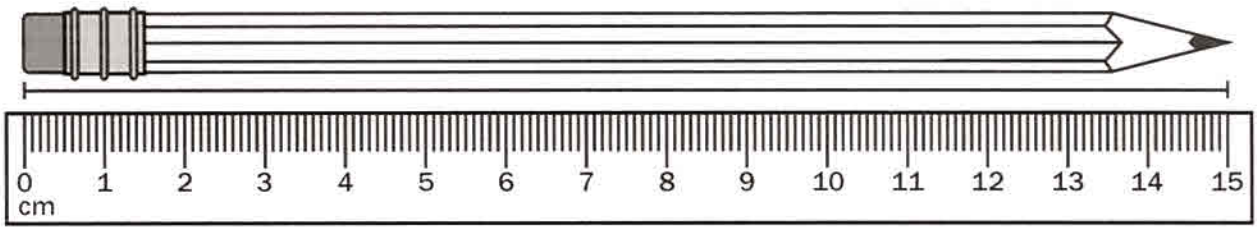

15 cm

c.

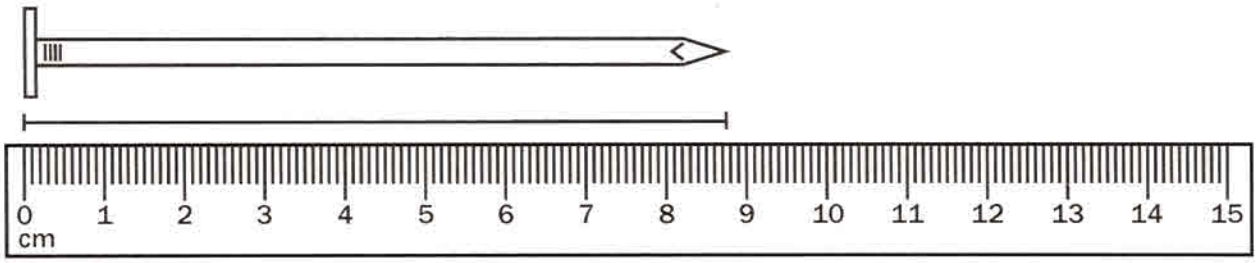

8 cm 7 mm.

d.

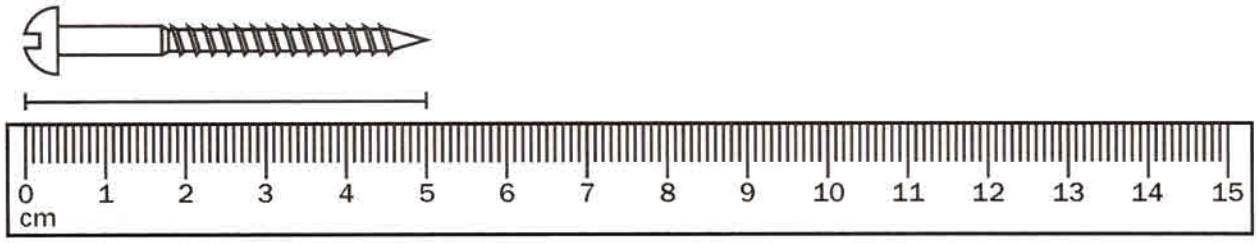

5 cm