Connaissance des nombres

- comprendre et déterminer la valeur des chiffres en fonction de leur position dans un nombre
- identification des dizaines
- comparer des nombres

Pour chaque nombre, entoure le chiffre des dizaines.

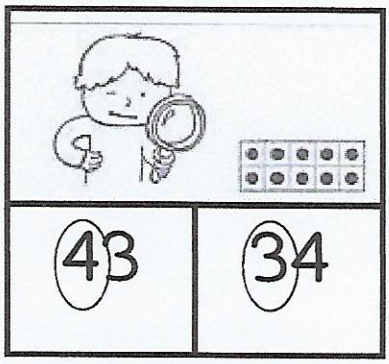

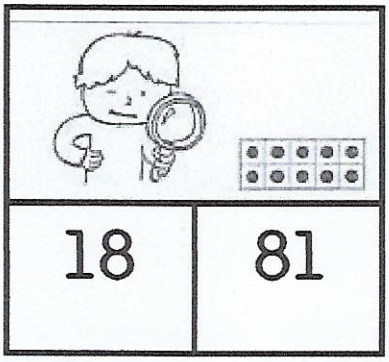

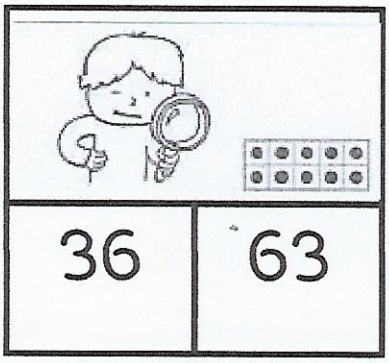

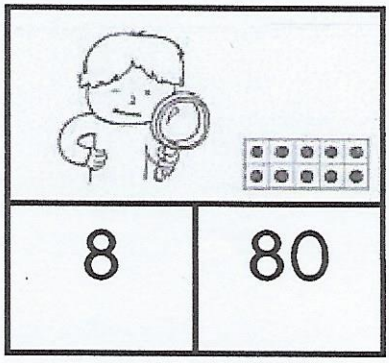

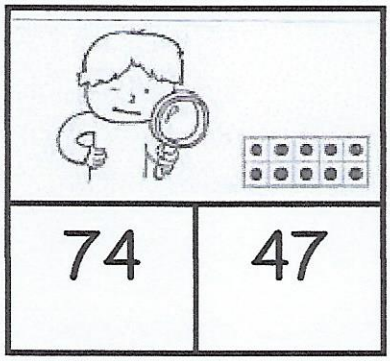

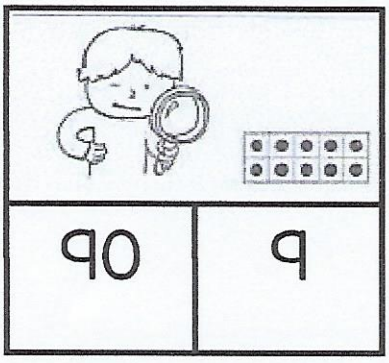

Dans chaque groupe de nombres , entoure le nombre le plus grand.

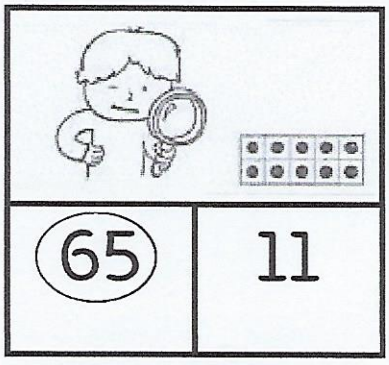

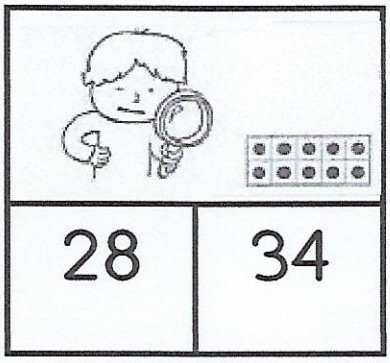

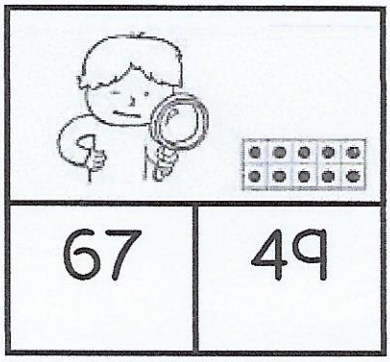

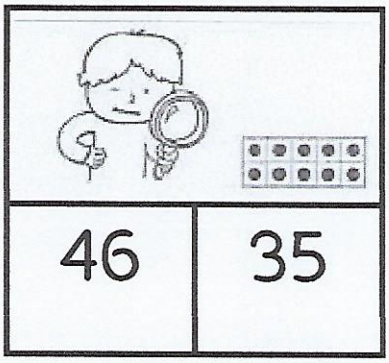

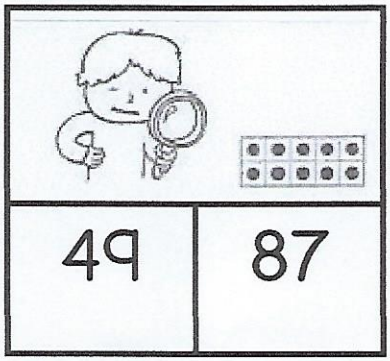

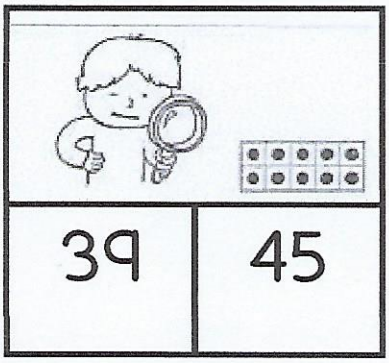