Prénom : _____ Date : _____

3...2...1...	LES NOMBRES	Les dizaines	2

Echange, chaque fois que cela est possible,
10 unités ■ contre une dizaine ○.

Ecris le nombre obtenu.

dizaines○	unités■
	■ ■ ■ ■ ■ ■ ■ ■ ■ ■ ■ ■ ■ ■ ■ ■

dizaines○	unités■
	■ ■

dizaines○	unités■
	■ ■ ■ ■ ■ ■ ■ ■ ■ ■ ■ ■ ■ ■ ■ ■ ■ ■

dizaines○	unités■
	■ ■

dizaines○	unités■
	■ ■ ■ ■ ■ ■ ■ ■ ■ ■ ■ ■ ■

dizaines○	unités■
	■ ■ ■ ■ ■ ■ ■ ■ ■ ■

Reproduction interdite hors du cadre de la classe

© Les coccinelles