Connaissance des nombres

- comprendre et déterminer la valeur des chiffres en fonction de leur position dans un nombre
- représentation des dizaines et des unités

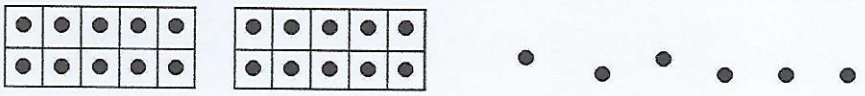

Entoure le nombre qui correspond à la représentation.

26

62

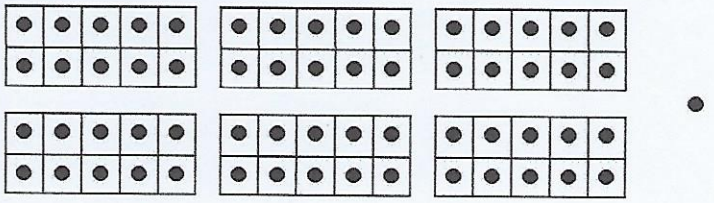

16

61

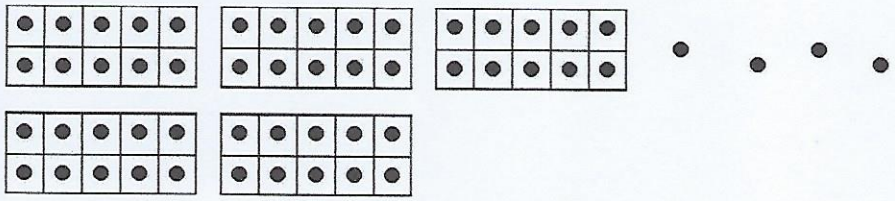

45

54

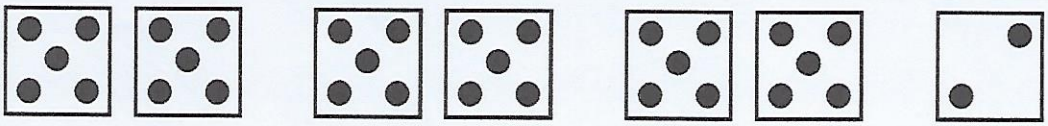

23

32

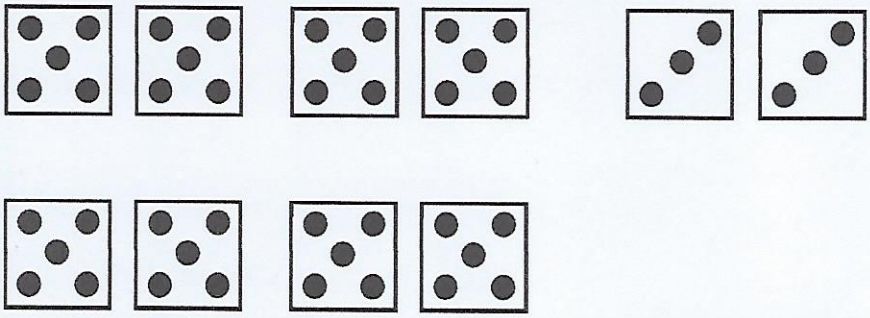

46

64