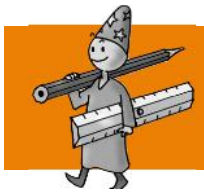

Géométrie

L'angle droit

1

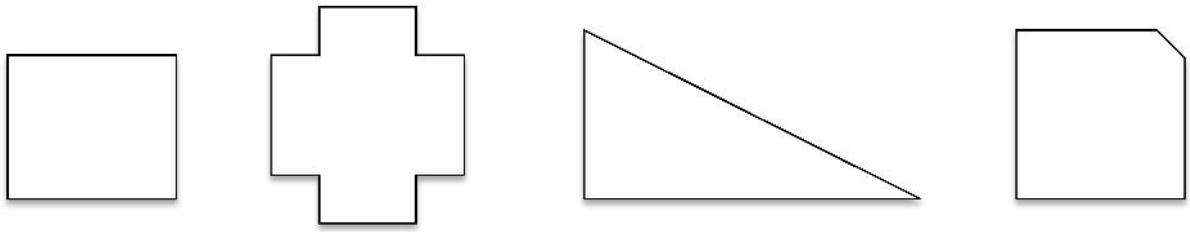

Pour chaque forme entoure les angles droits:

2

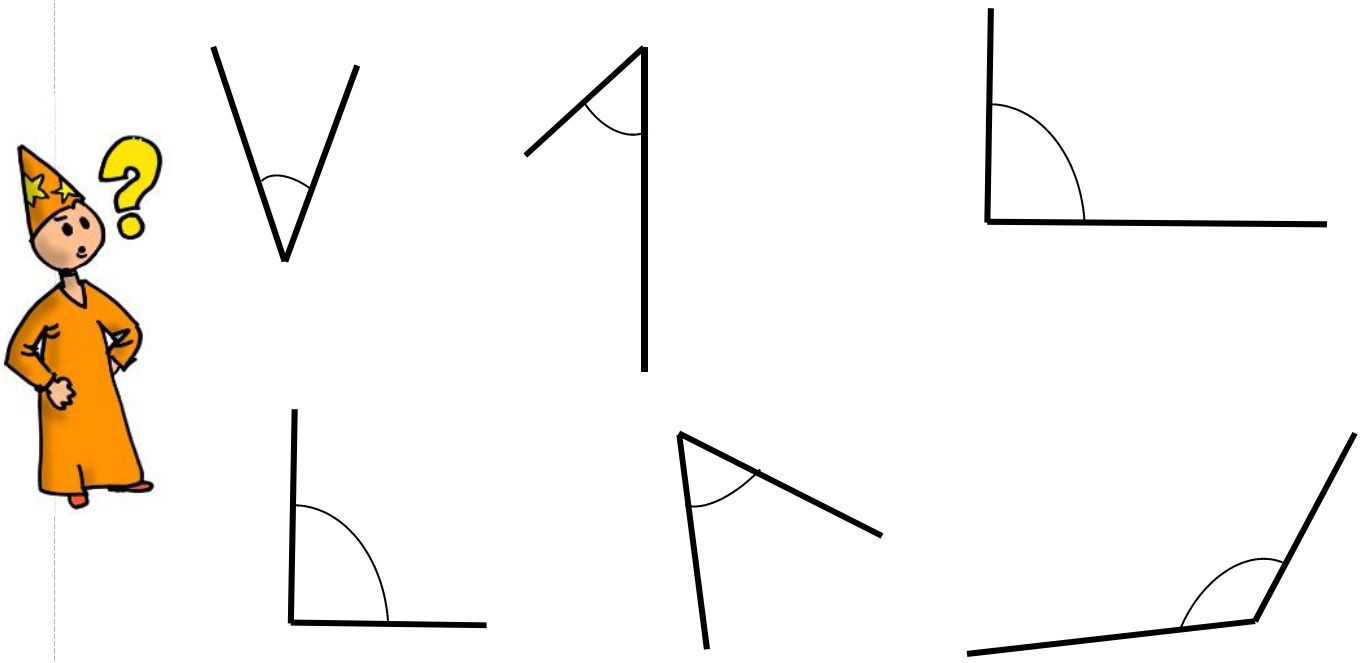

Entoure seulement les angles droits:

3 Indique combien il y a d'angles droits:

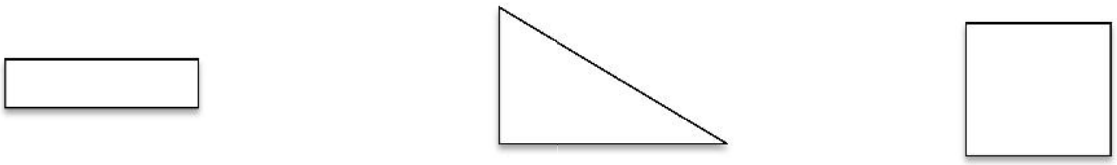

_____ _____ _____

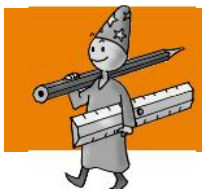

Géométrie

Le carré et le rectangle

1

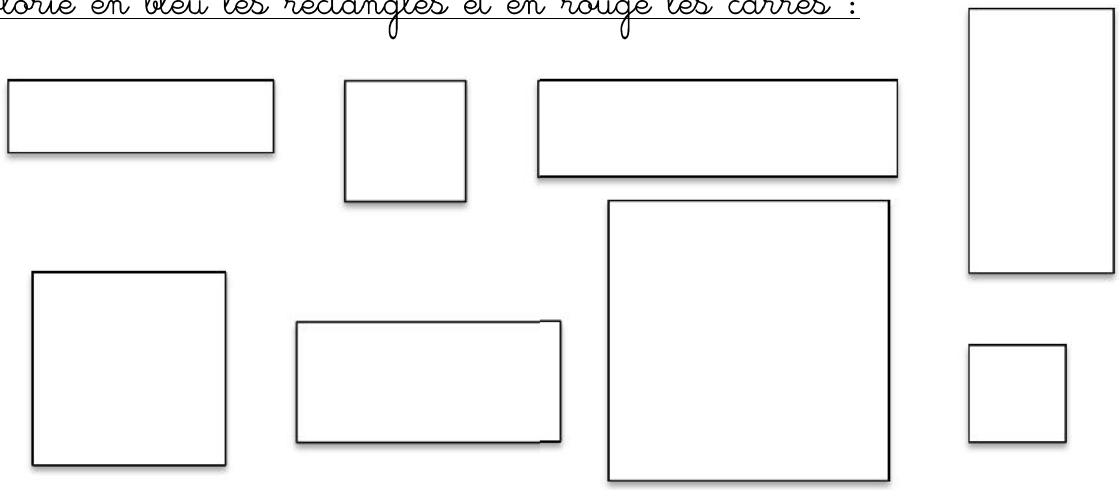

Colorie en bleu les rectangles et en rouge les carrés :

2

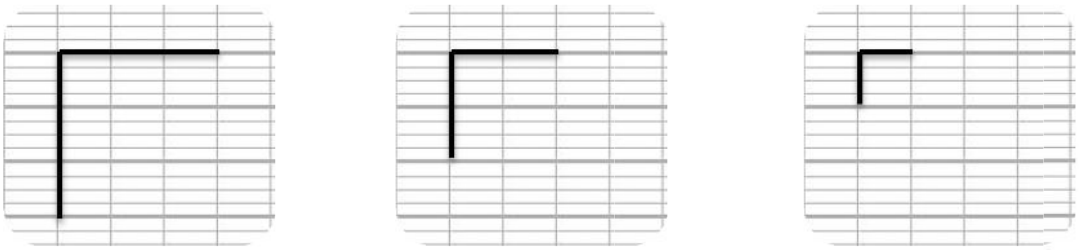

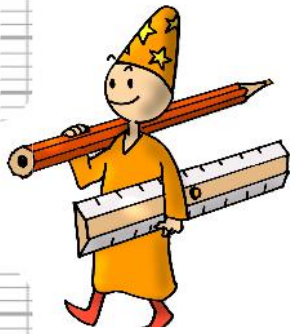

Complète la forme avec ta règle pour réaliser un carré :

3

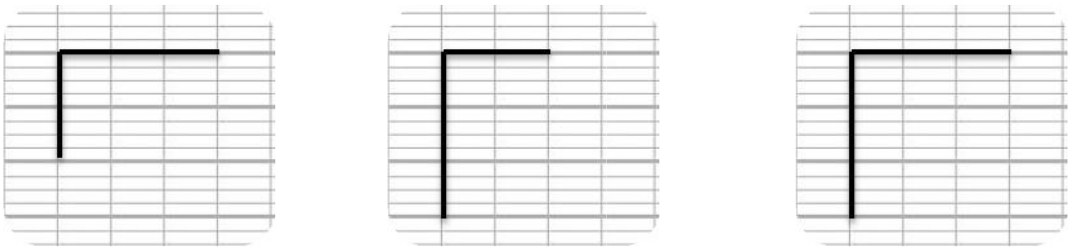

Complète la forme avec ta règle pour réaliser un rectangle :

4

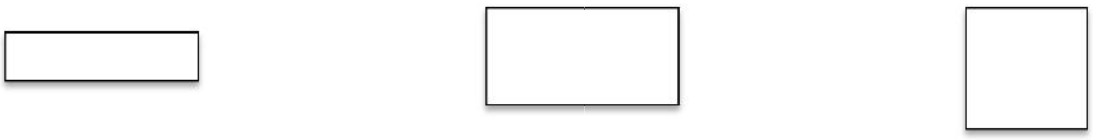

Ecris s'il s'agit d'un carré ou d'un rectangle:

_____ _____ _____