Géométrie

CM1

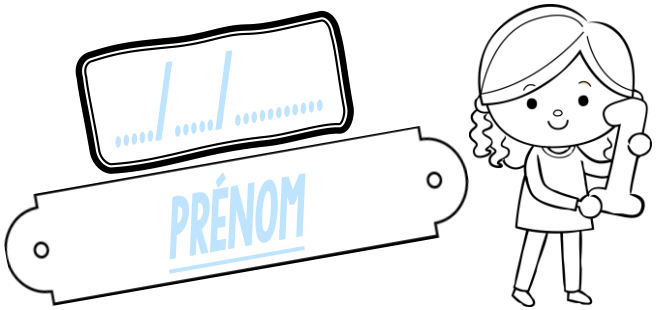

①

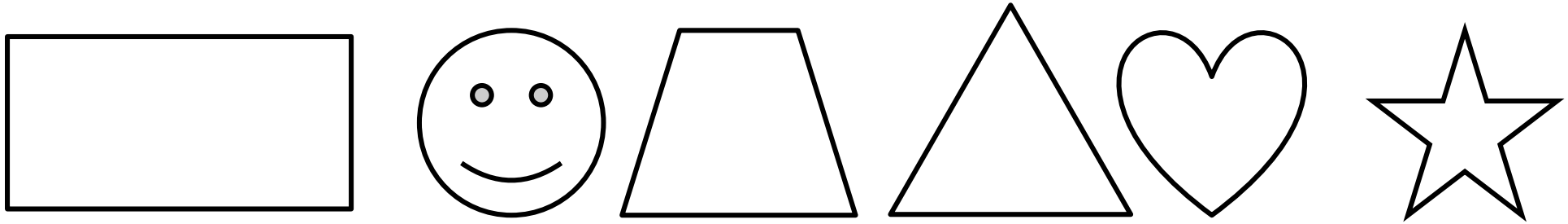

Trace le(s) axe(s) de symétrie de ces figures.

②

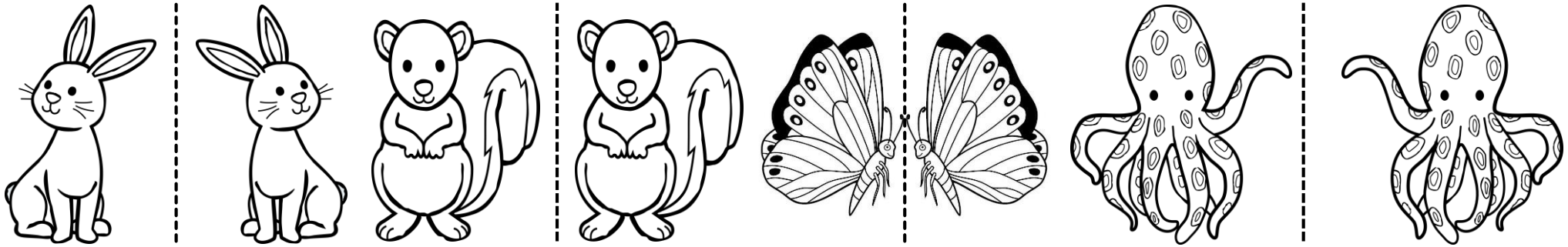

Les droites en pointillé servent-elles d'axes de symétrie ?

Oui Non Oui Non Oui Non Oui Non

③ Dans ton cahier, trace un carré de 6 carreaux de côté, puis trace ses axes de symétrie.

Géométrie

CM1

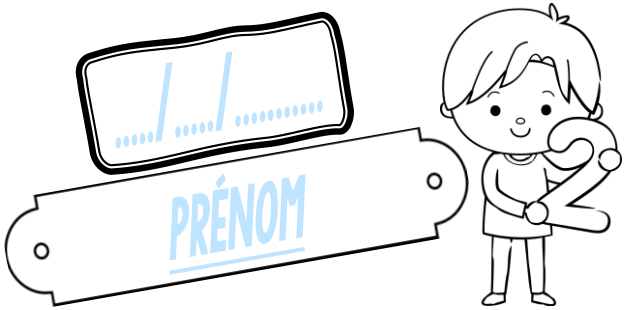

①

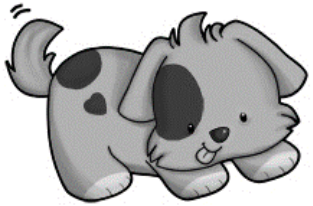

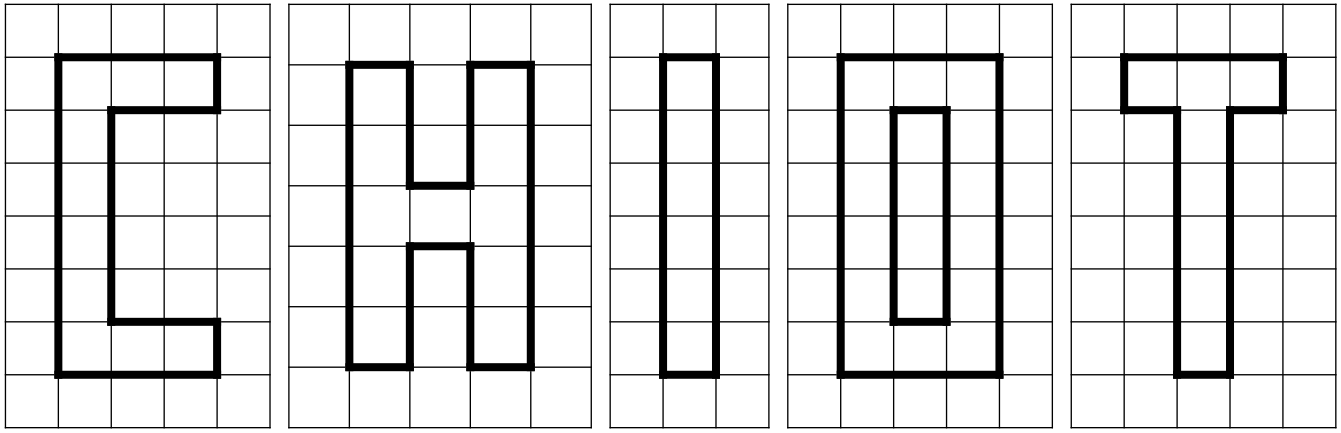

Trace le(s) axe(s) de symétrie des lettres du mot « chiot ».

②

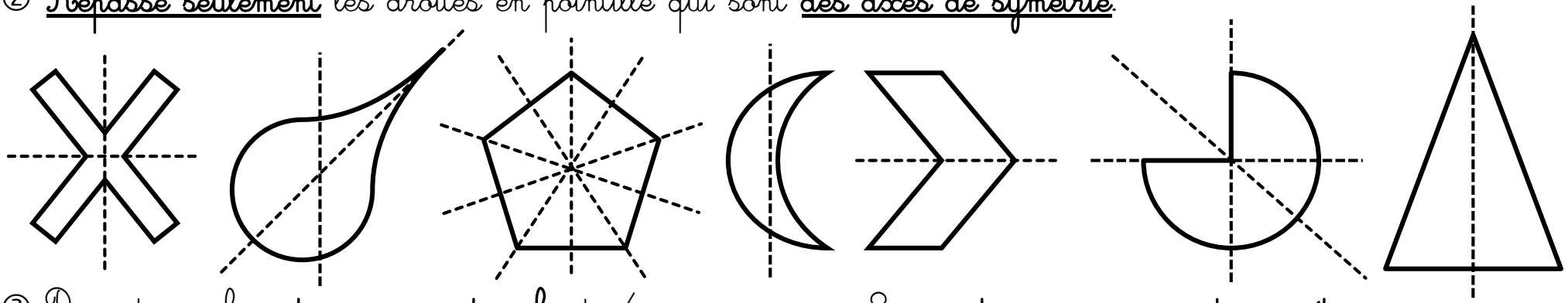

Repasse seulement les droites en pointillé qui sont **des axes de symétrie**.

③ Dans ton cahier, **trace un rectangle** de 4 carreaux sur 8, puis **trace ses axes de symétrie**.

Géométrie

CM1

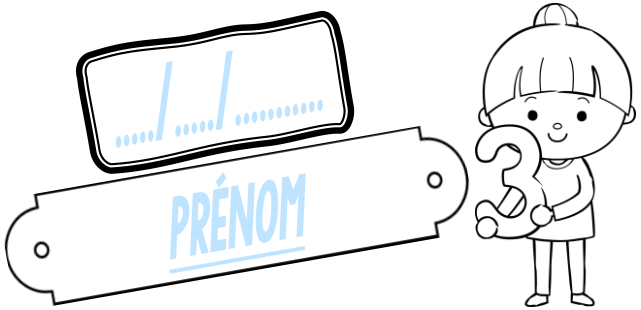

Colorie l'intrus en bleu !

①

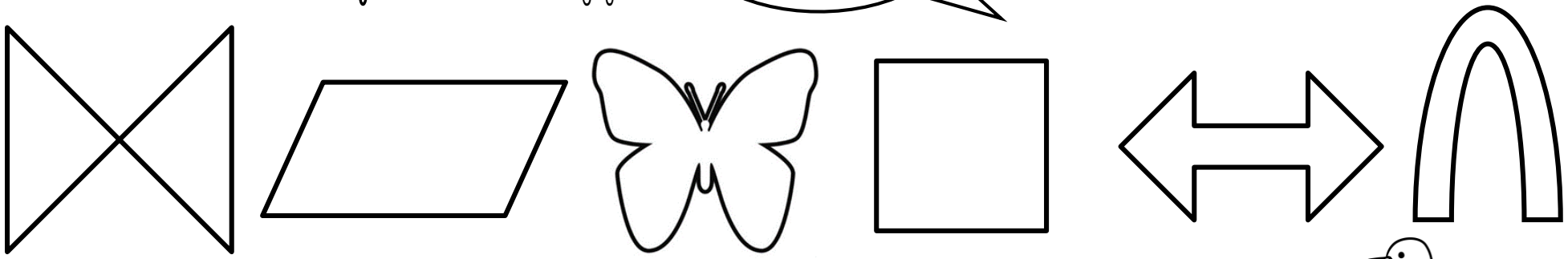

Trace le(s) axe(s) de symétrie de ces figures.

②

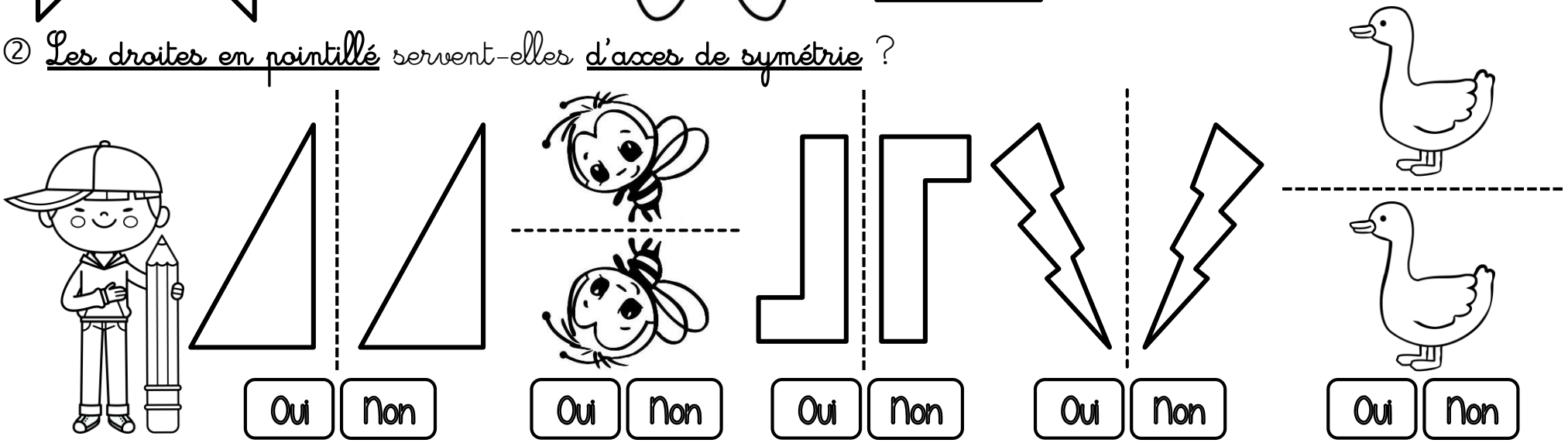

Les droites en pointillé servent-elles d'axes de symétrie ?

③ Dans ton cahier, trace un cercle de 4 cm de rayon, puis trace ses axes de symétrie.

Géométrie

CM1

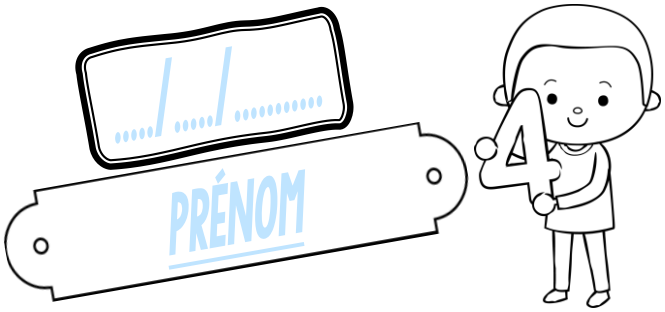

①

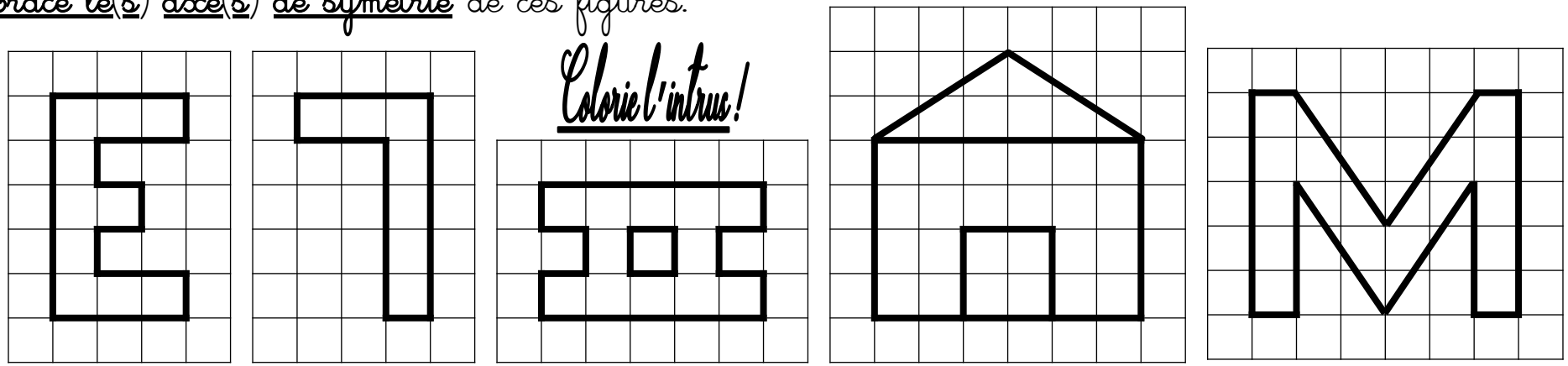

Trace le(s) axe(s) de symétrie de ces figures.

Colorie l'intrus !

②

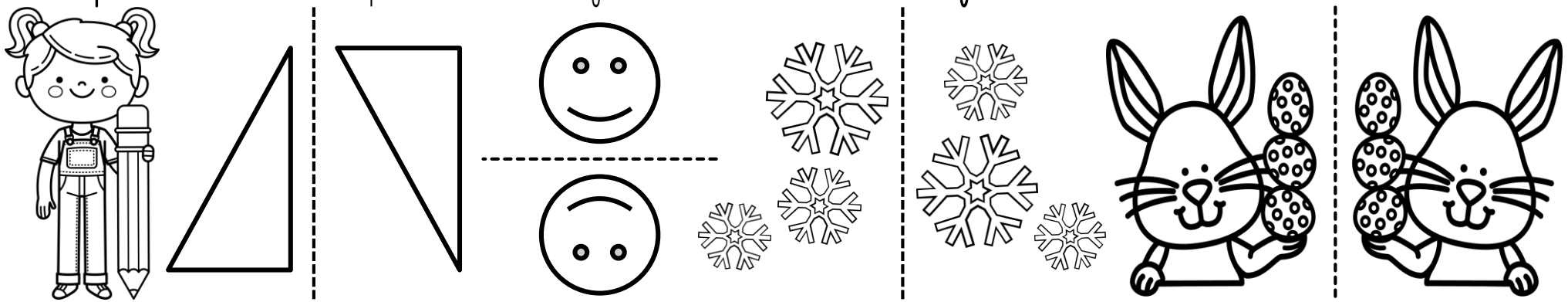

Repasse la droite en pointillé en rouge si elle sert d'axe de symétrie.

③ Dans ton cahier, trace une figure n'ayant qu'un seul axe de symétrie !