COMPTER	Je compte jusqu'à… 15

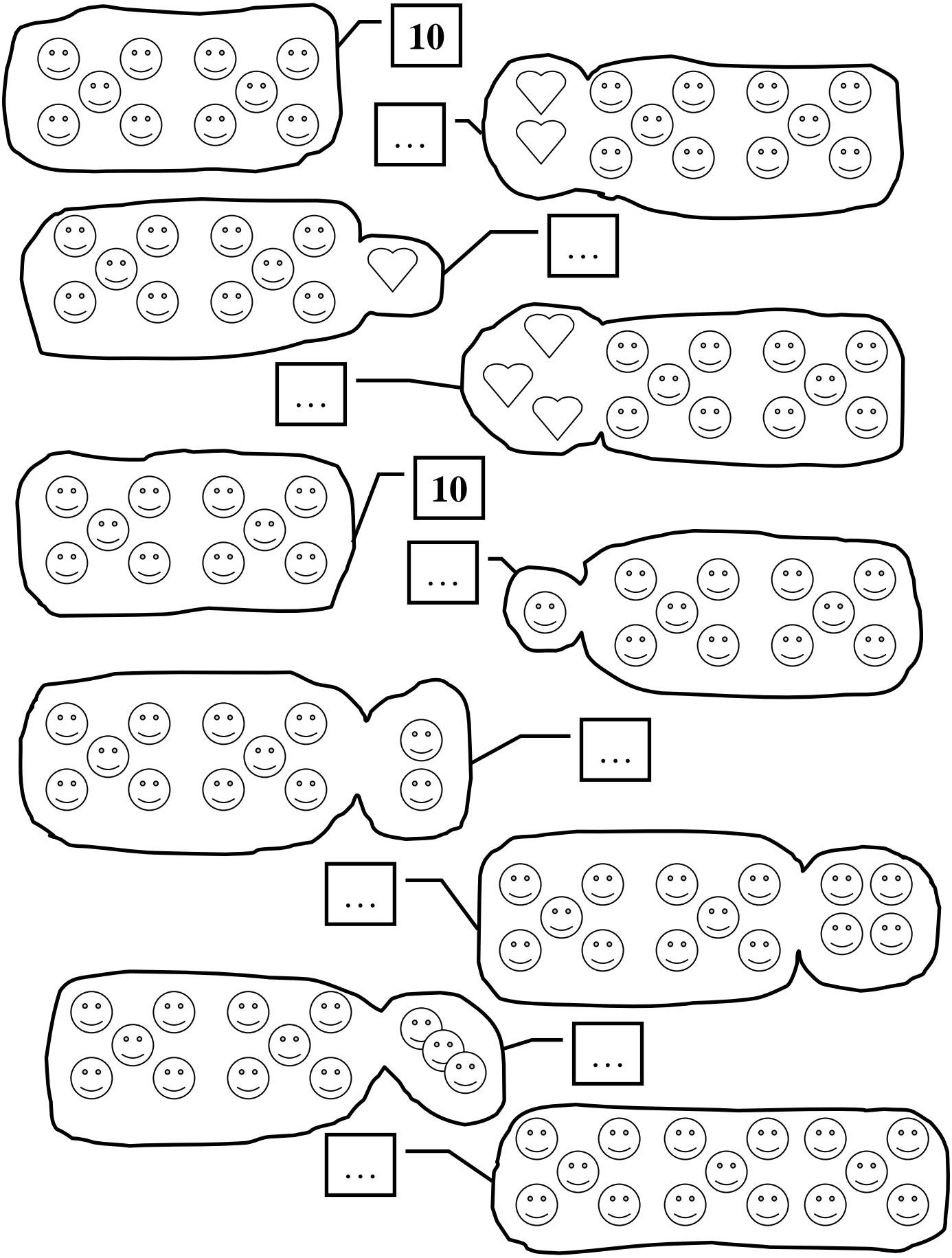

- **Combien y a-t-il d'objets dans chacune des collections suivantes ?**

1-2-3-4-5-6-7-8-9-10-11-12-13-14-15