# Mathématiques

**CP**

## 1 Complète ce qui manque:

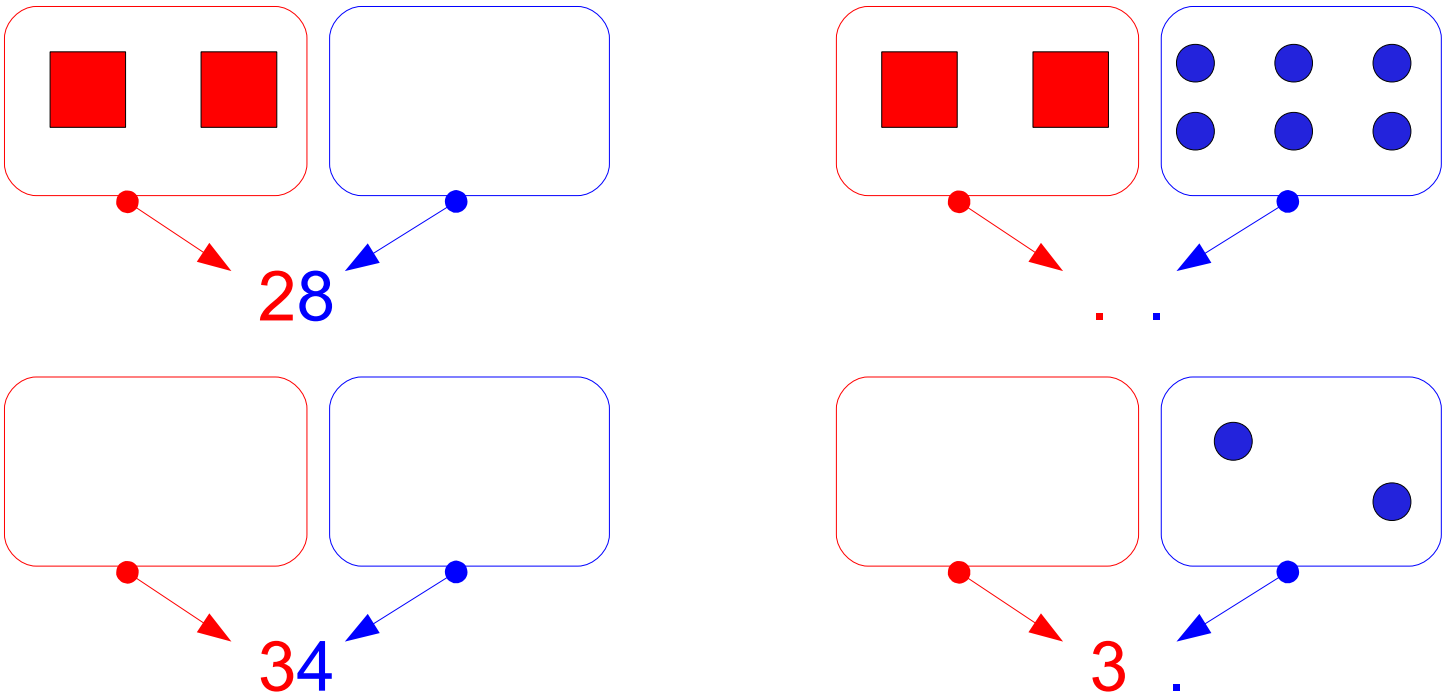


## 2 Complète ce tableau:

| | | |
|---|---|---|
| 25 | 20 5 | 25 = 20 + 5 |
| 21 | ..... | 21 = .... + ... |
| 32 | ..... | 32 = .... + ... |
| 37 | ..... | 37 = .... + ... |
| 35 | ..... | 35 = .... + ... |

http://zaubette.eklablog.com

# Mathématiques

**CP**

## 1 Complète ce qui manque:

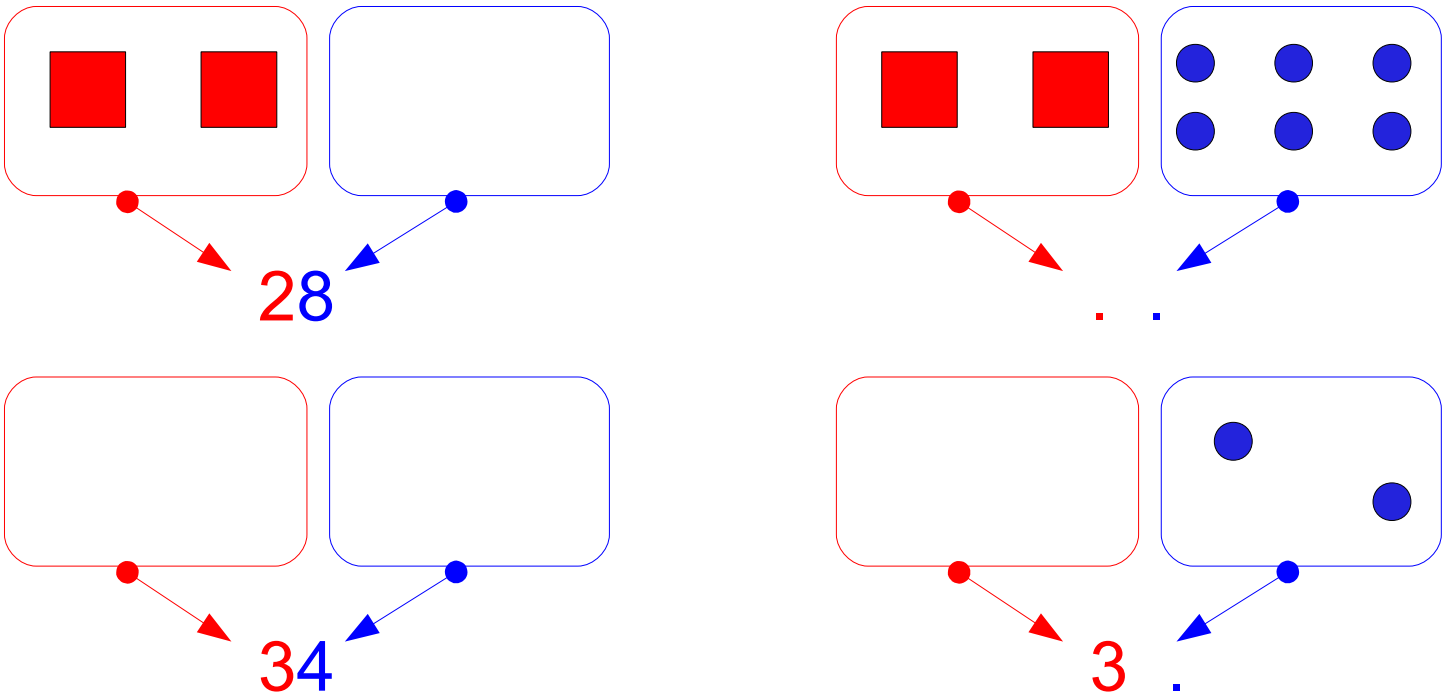


## 2 Complète ce tableau:

| | | |
|---|---|---|
| 25 | 20 5 | 25 = 20 + 5 |
| 21 | ..... | 21 = .... + ... |
| 32 | ..... | 32 = .... + ... |
| 37 | ..... | 37 = .... + ... |
| 35 | ..... | 35 = .... + ... |

http://zaubette.eklablog.com